2 एक से नौ तक की संख्याएँ

उतने ही जितने कि

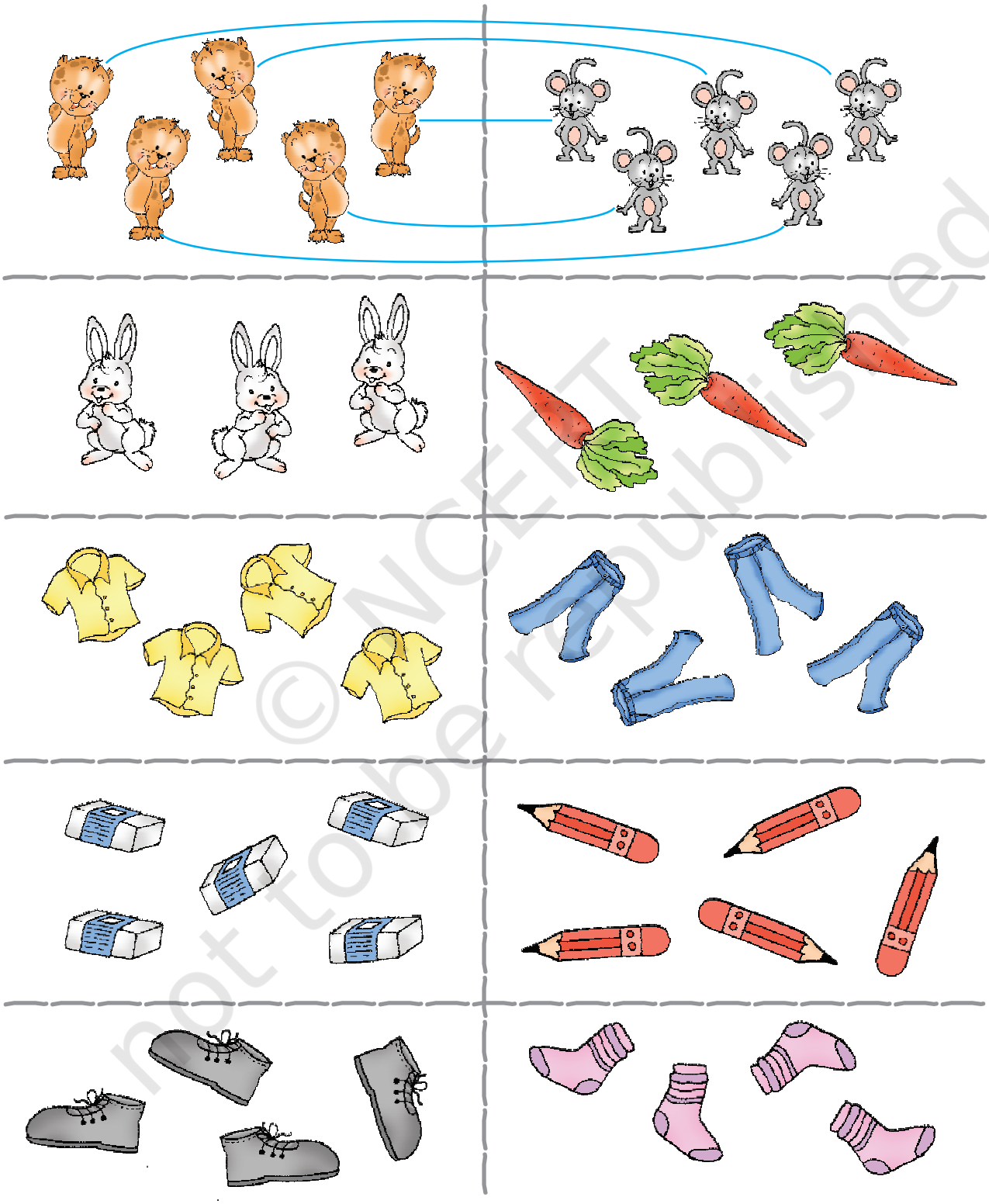

शिक्षकों के लिए

संख्याओं की समझ के लिए पृष्ठ 138 पर जाएँ।

© NCERT not to be republished

अधिक या कम

अधिक पर (✓) निशान लगाइए।

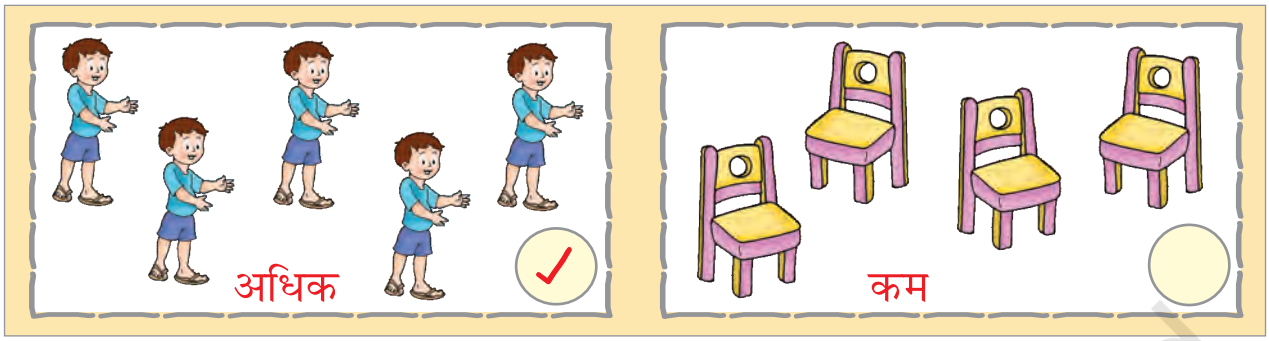

अधिक पर (✓) निशान लगाइए।

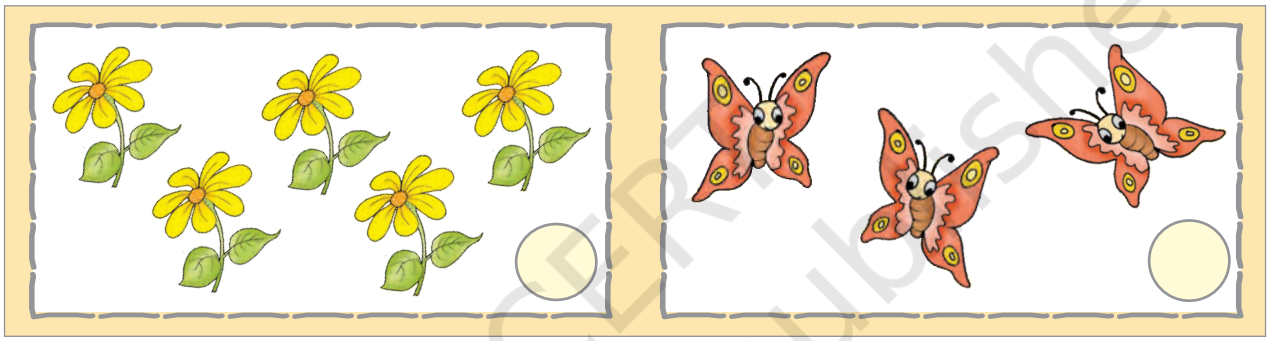

कम पर (✓) निशान लगाइए।

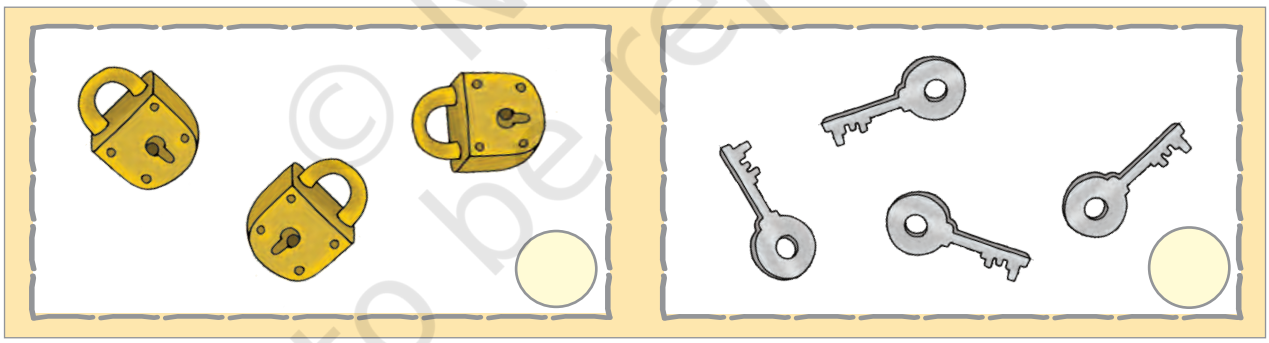

कम पर (✓) निशान लगाइए।

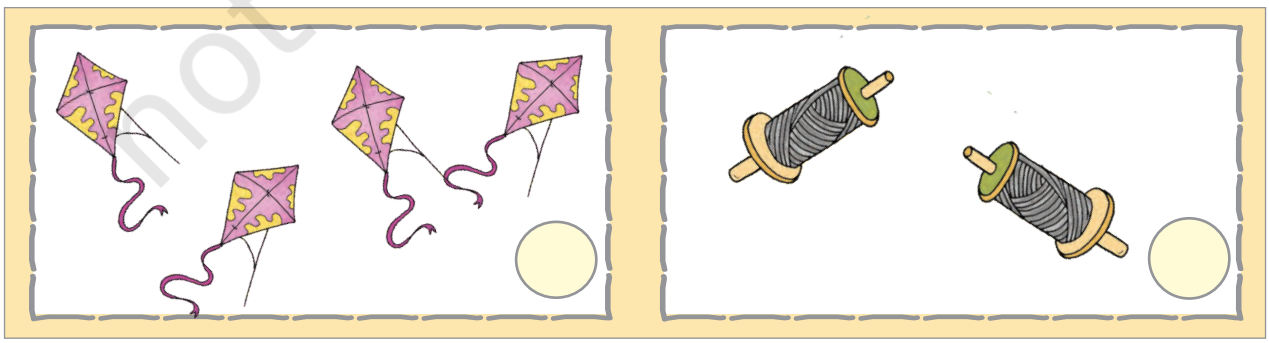

© NCERT not to be republished

गिनना

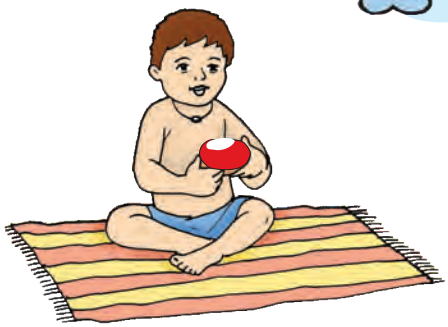

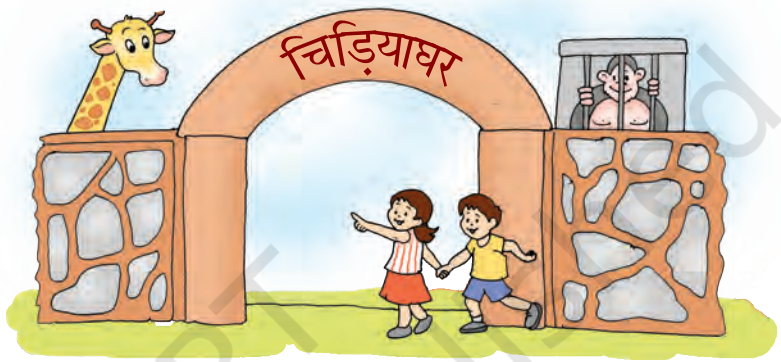

एक एक एक
छोटा बच्चा एक
खा रहा है सेब।

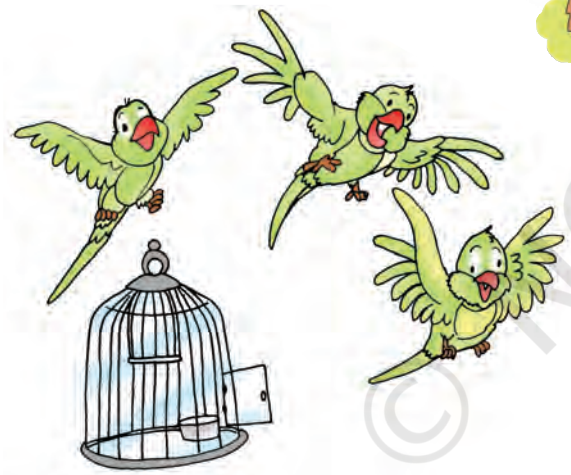

दो दो दो
छोटे बच्चे दो
पहुँचे चिड़ियाघर को।

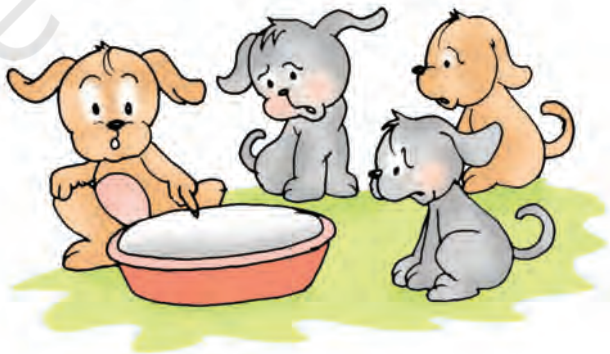

तीन तीन तीन
नन्हे तोते तीन
उड़कर गए चीन।

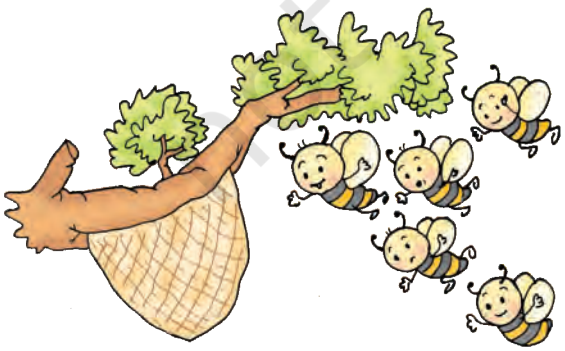

चार चार चार
छोटे पिल्ले चार
खाएँ अपना आहार।

पाँच पाँच पाँच
मधुमक्खियाँ पाँच
छत्ते के पास रही हैं नाच।

© NCERT not to be republished

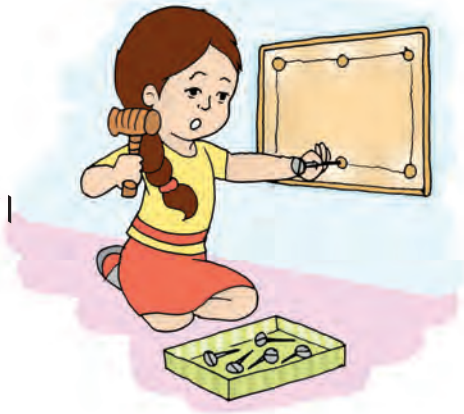

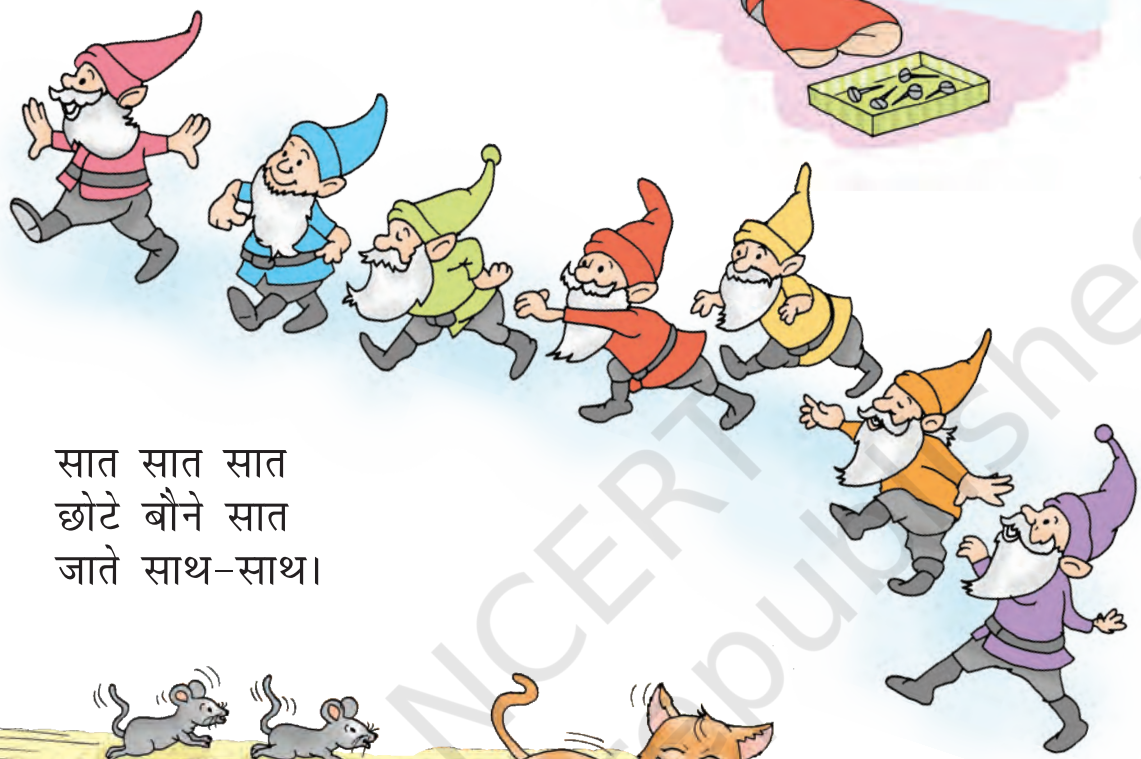

छः छः छः
सुनीता के पास कीलें छः
ठोक रही है ठक ठक ठक।

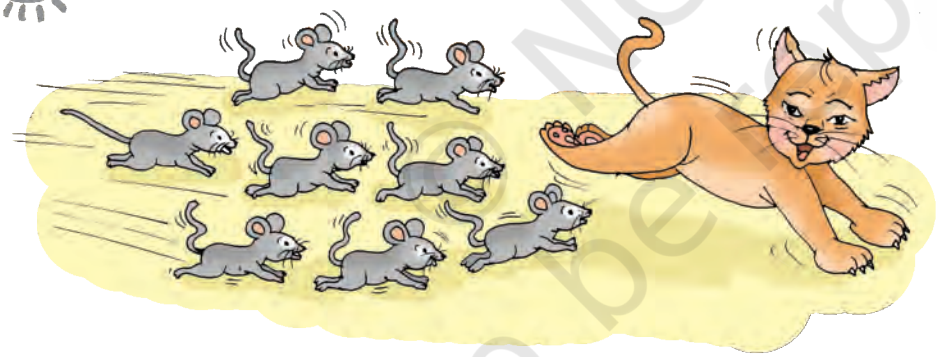

सात सात सात
छोटे बौने सात
जाते साथ-साथ।

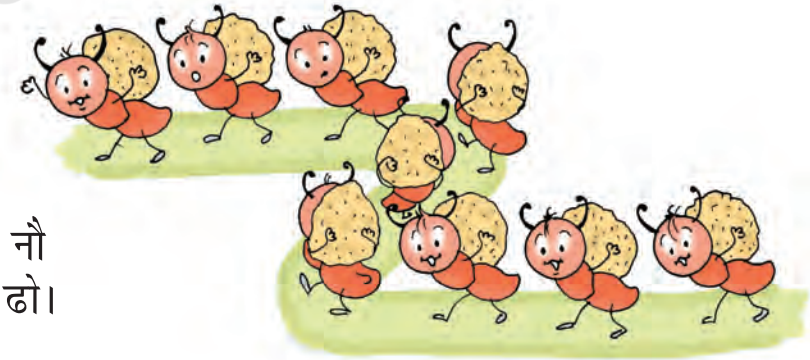

आठ आठ आठ
मोटे चूहे आठ
भगाएँ बिल्ली साथ साथ।

नौ नौ नौ
लाल चींटियाँ नौ
खाना रही हैं ढो।

© NCERT not to be republished

गिनिए और मिलाइए

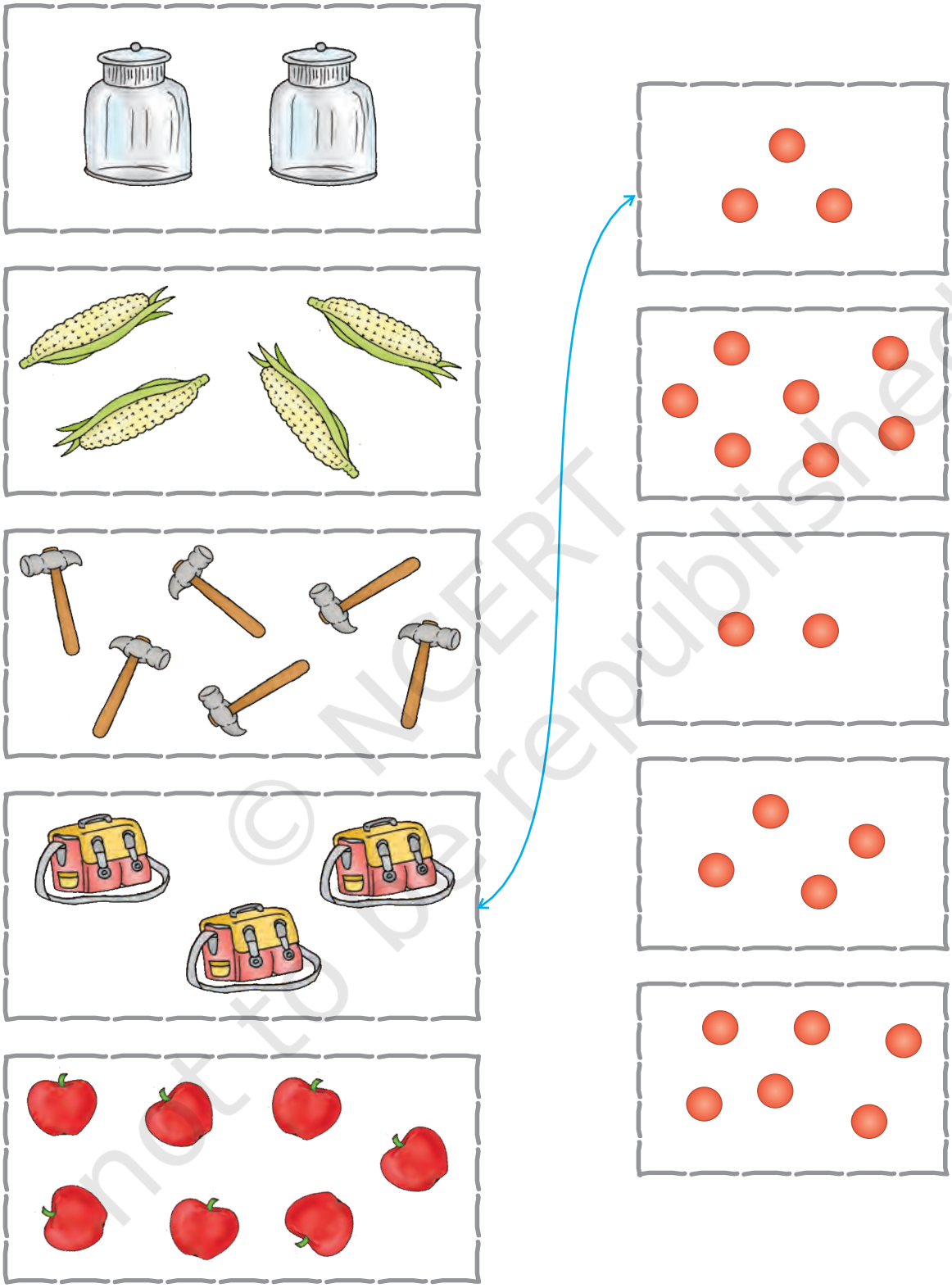

शिक्षकों के लिए

इस कार्यपत्रिका को कराने से पहले बच्चों की ठोस चीज़ों की मदद से गिनने के कई अनुभव दें।

© NCERT not to be republished

गिनिए और मिलाइए

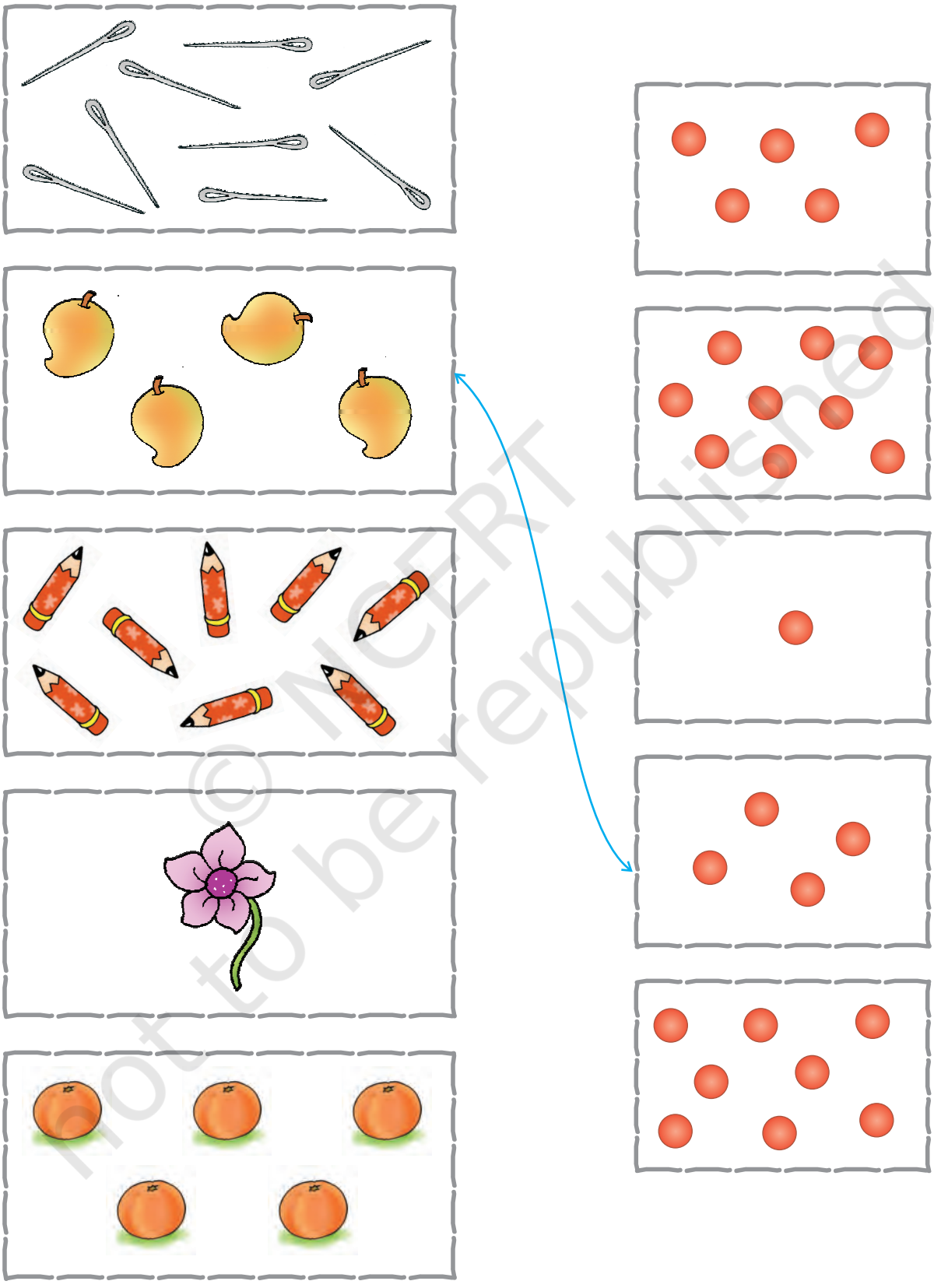

© NCERT not to be republished

एक

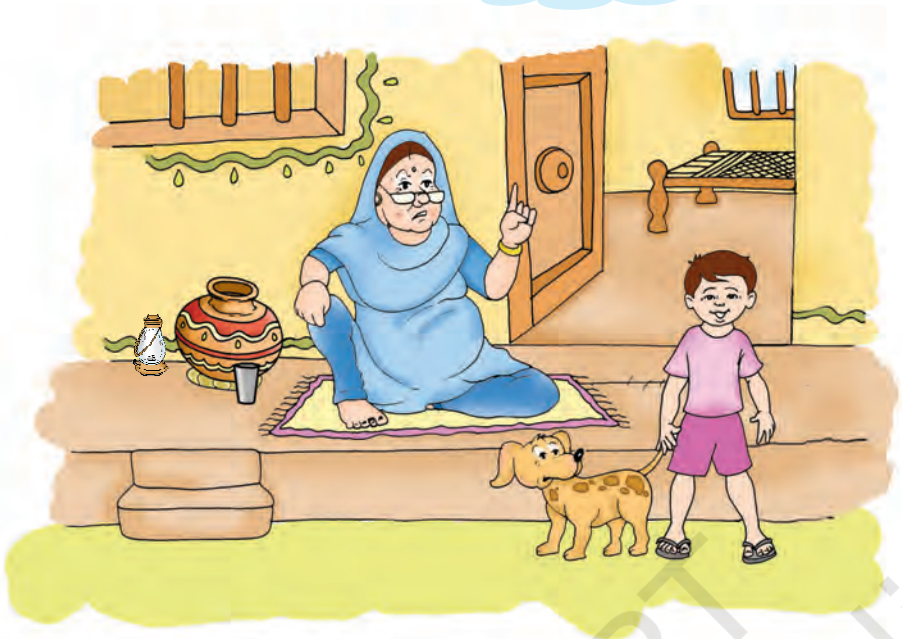

एक

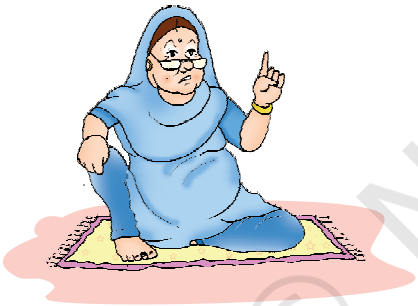

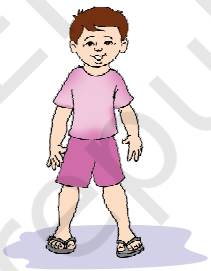

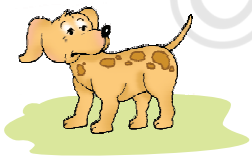

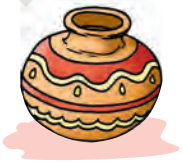

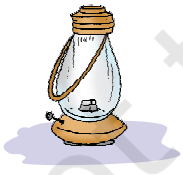

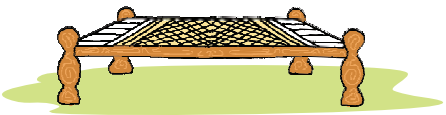

© NCERT not to be republished

दो

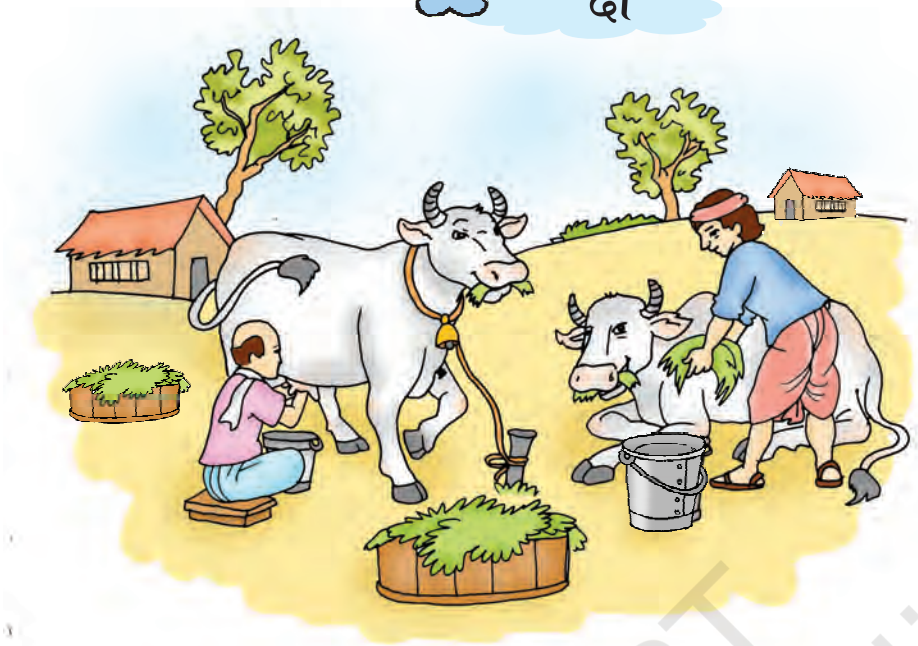

2

दो

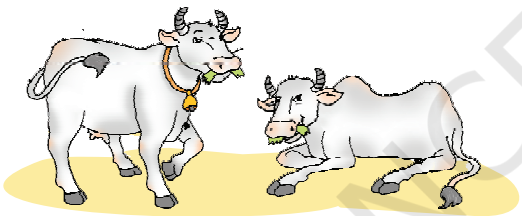

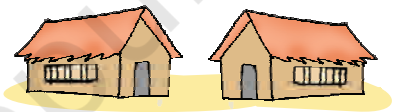

2

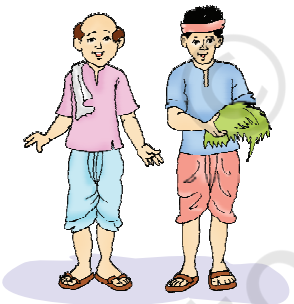

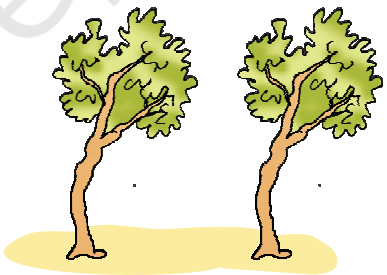

2

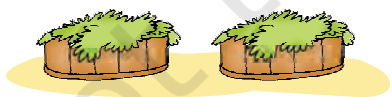

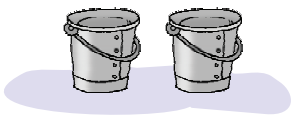

2

© NCERT not to be republished

तीन

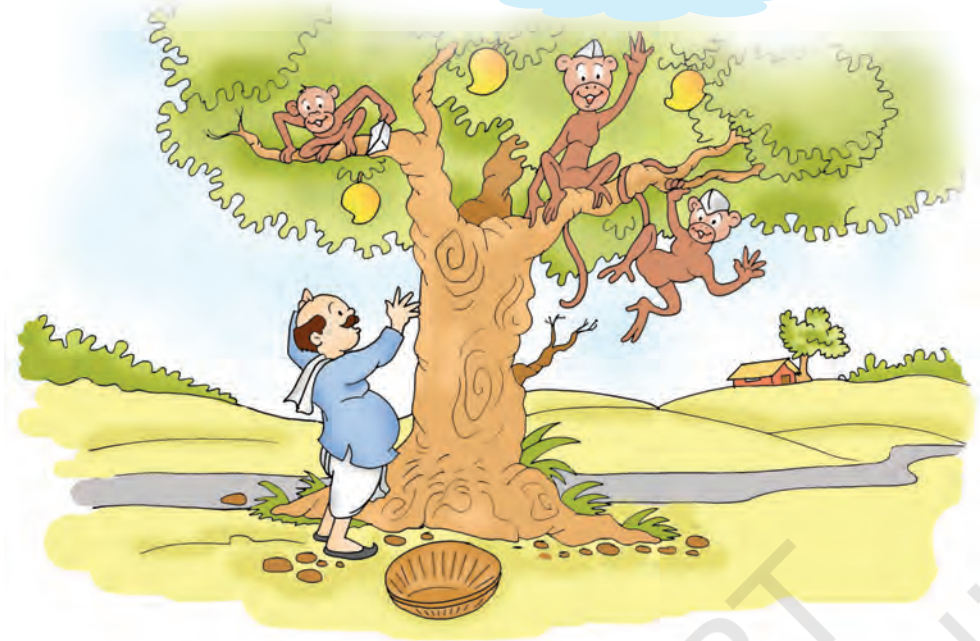

3

तीन

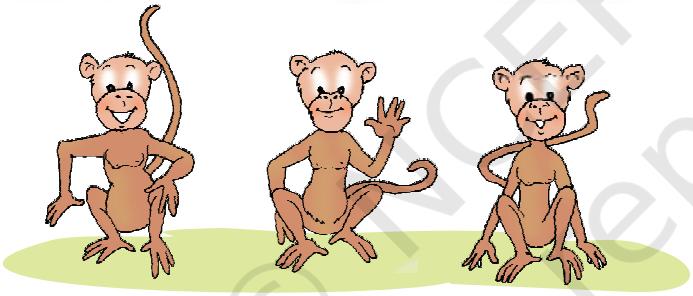

3

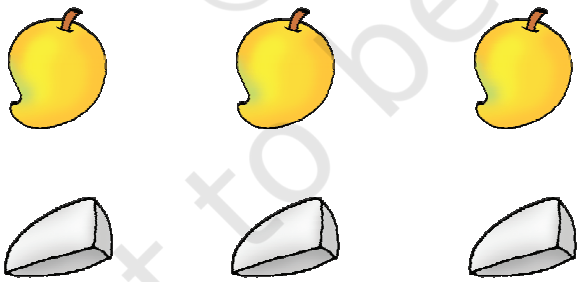

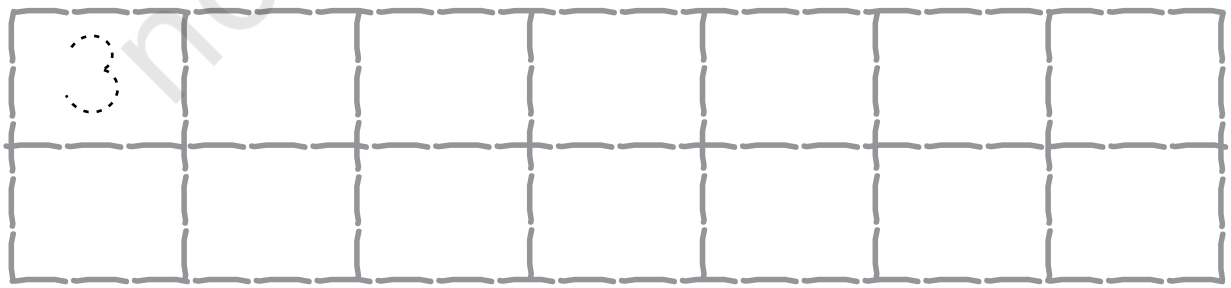

© NCERT not to be republished

चार

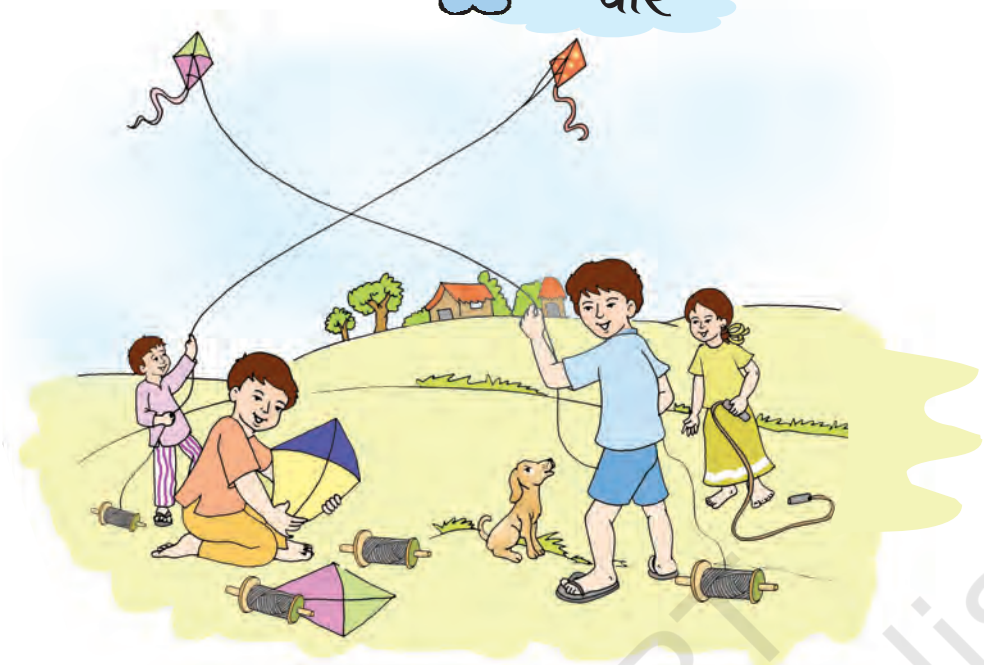

4

चार

4

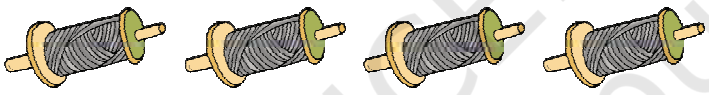

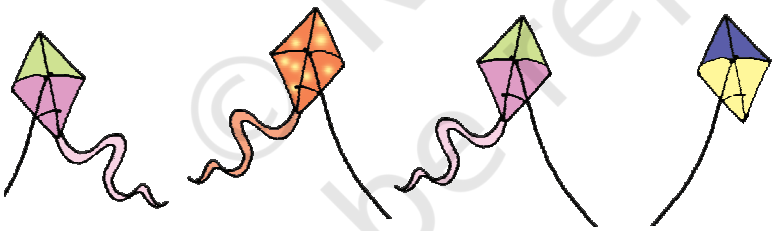

4

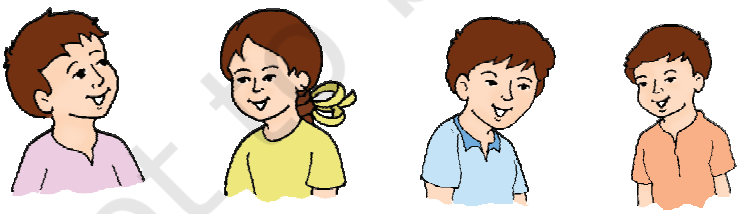

4

© NCERT not to be republished

पाँच

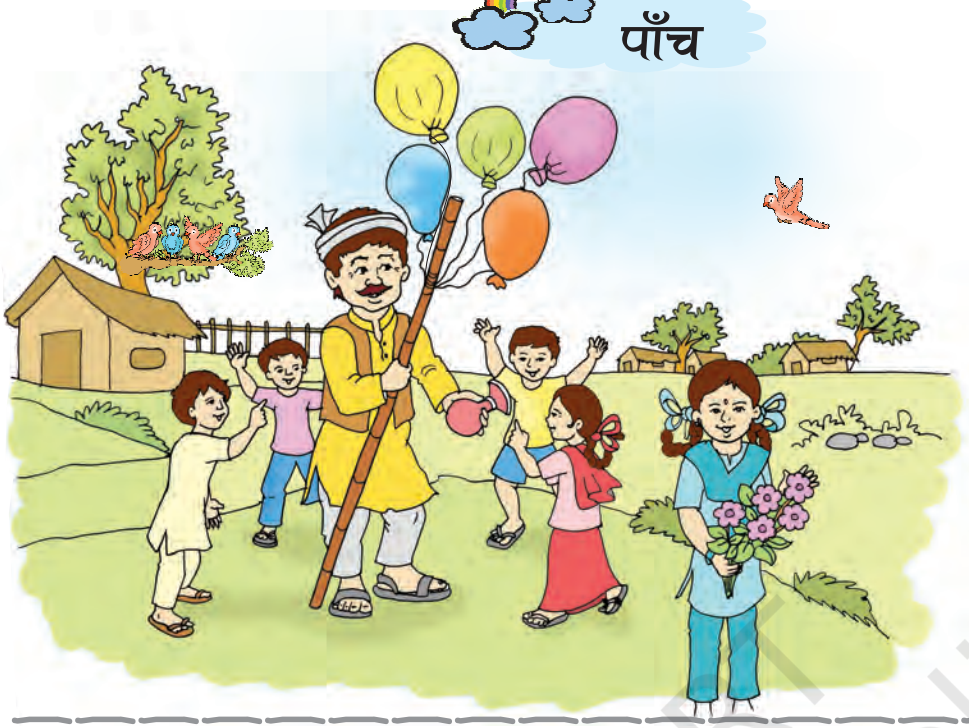

5

पाँच

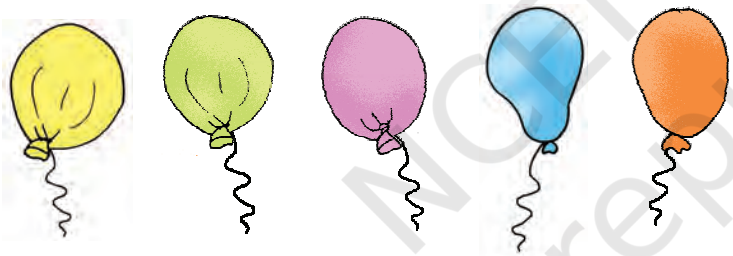

5

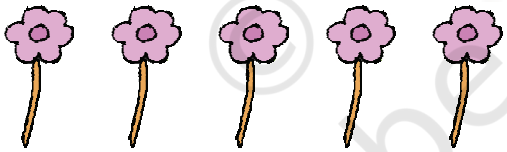

5

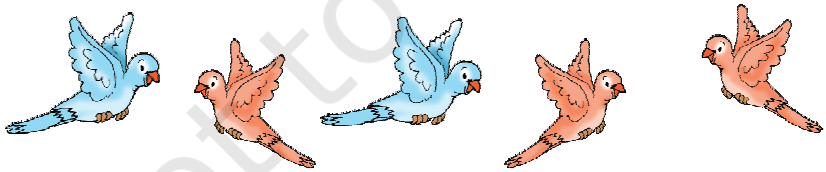

5

5

© NCERT not to be republished

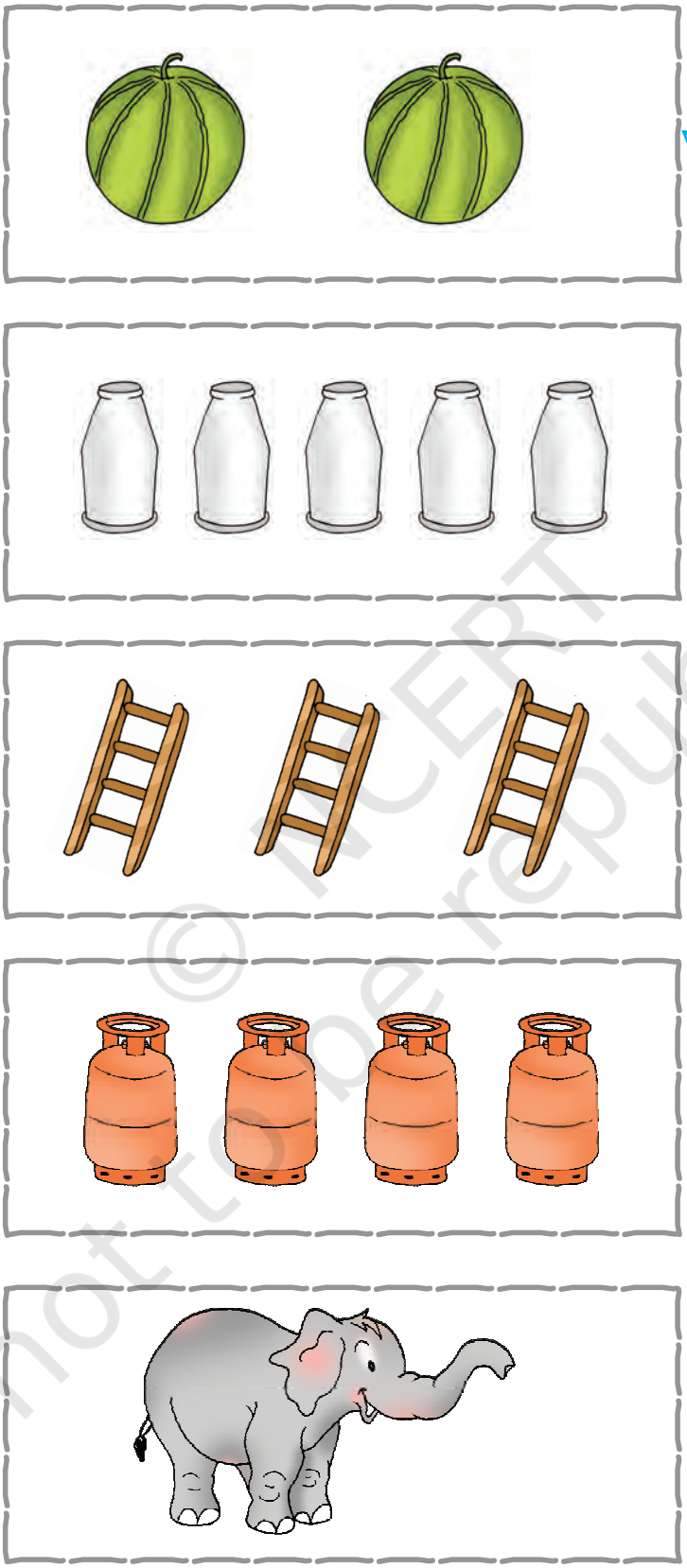

गिनिए और मिलाइए।

4

3

2

1

5

© NCERT not to be republished

समूह बनाइए।

५ बोतल

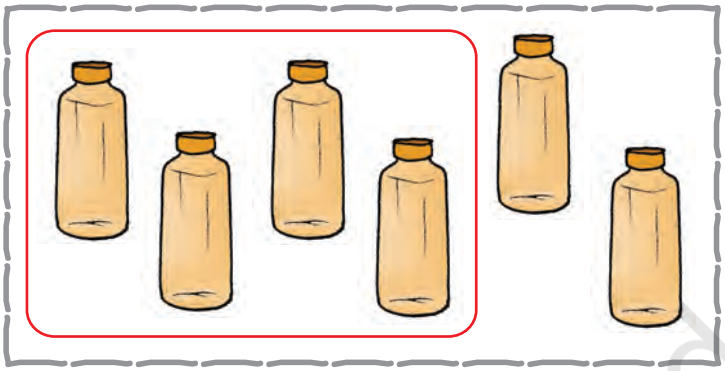

3 पेड़

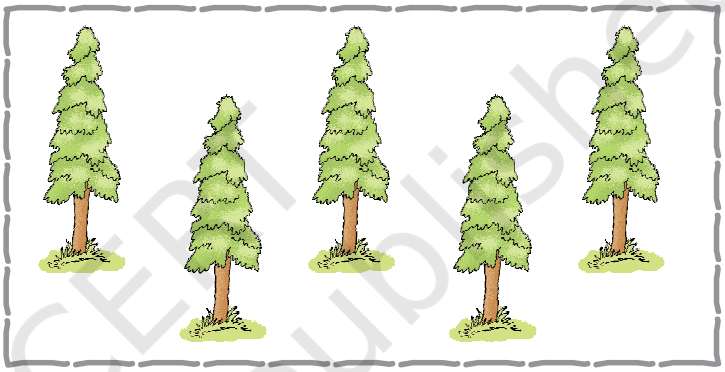

2 ड्रम

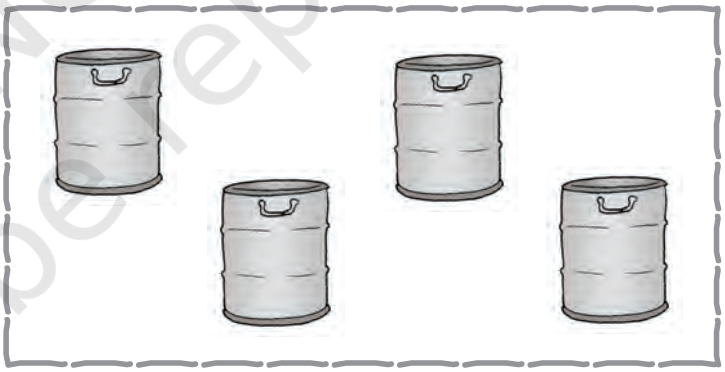

5 लालटेन

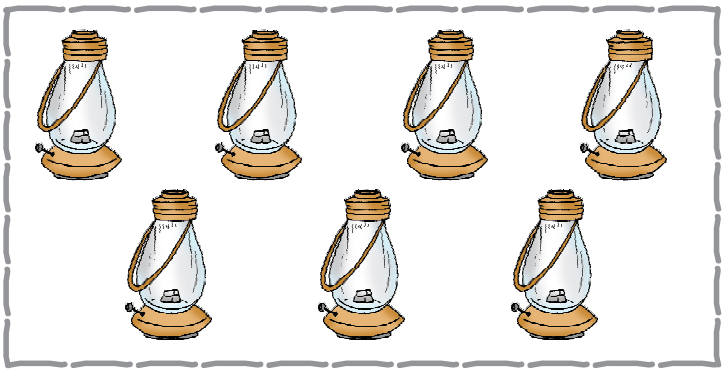

© NCERT not to be republished

किन्हीं 5 गुब्बारों में रंग भरिए।

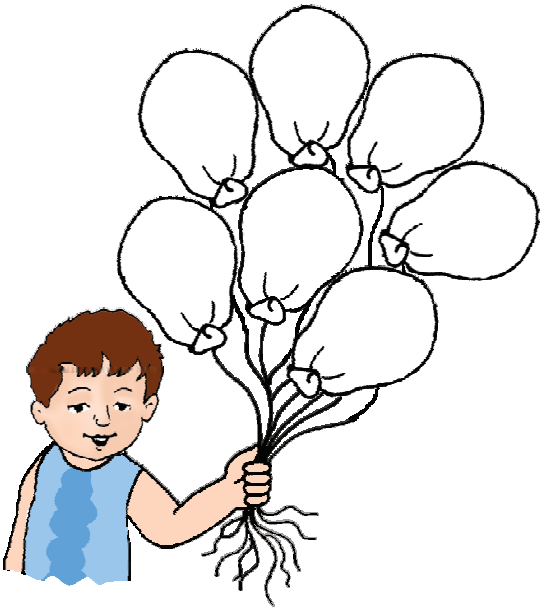

किन्हीं 4 फूलों में रंग भरिए।

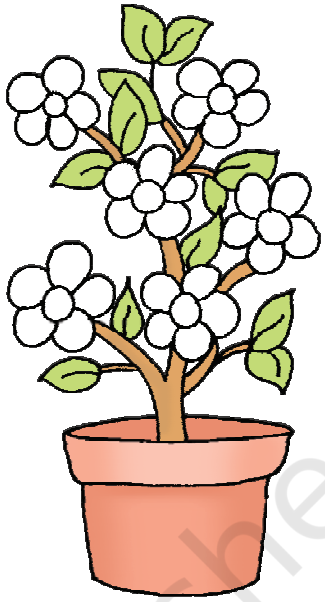

किन्हीं 2 पेड़ों में रंग भरिए।

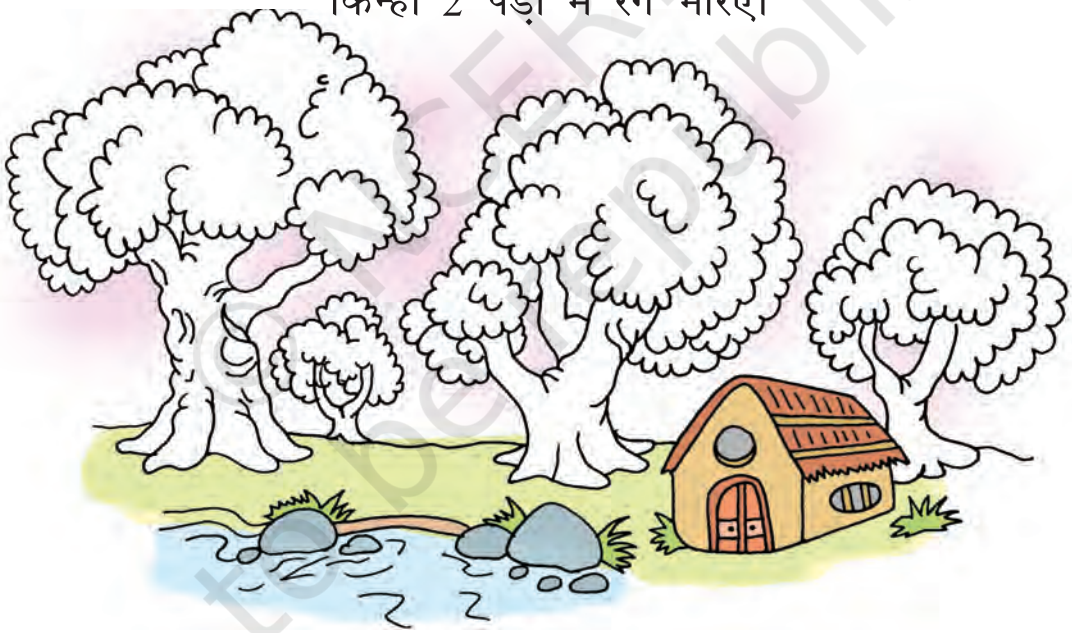

किन्हीं 3 नावों में रंग भरिए।

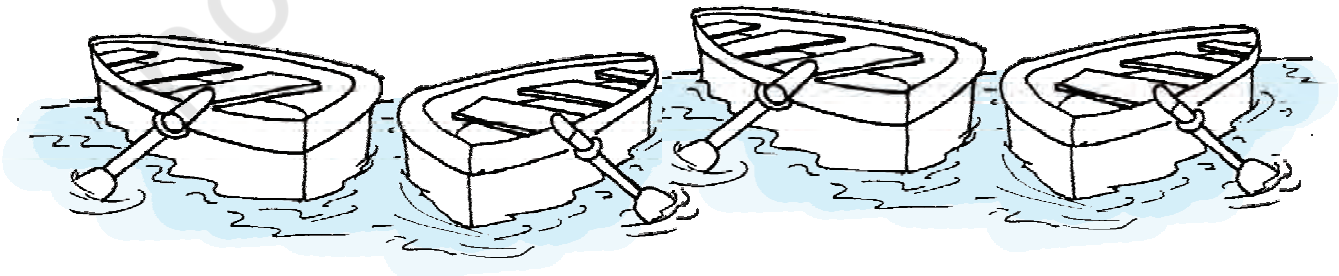

© NCERT not to be republished

छः

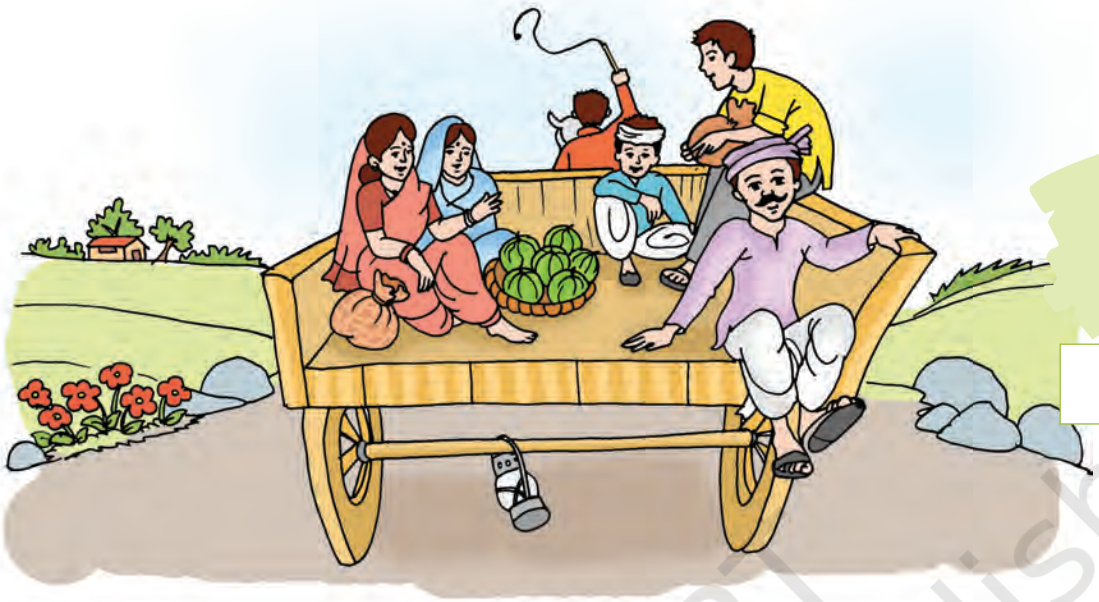

6

छः

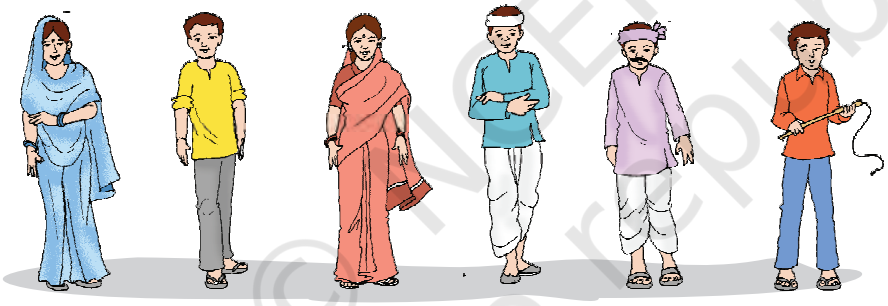

6

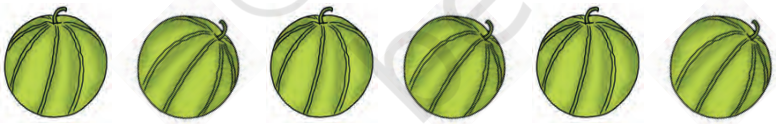

6

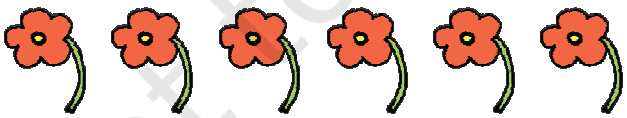

6

© NCERT not to be republished

सात

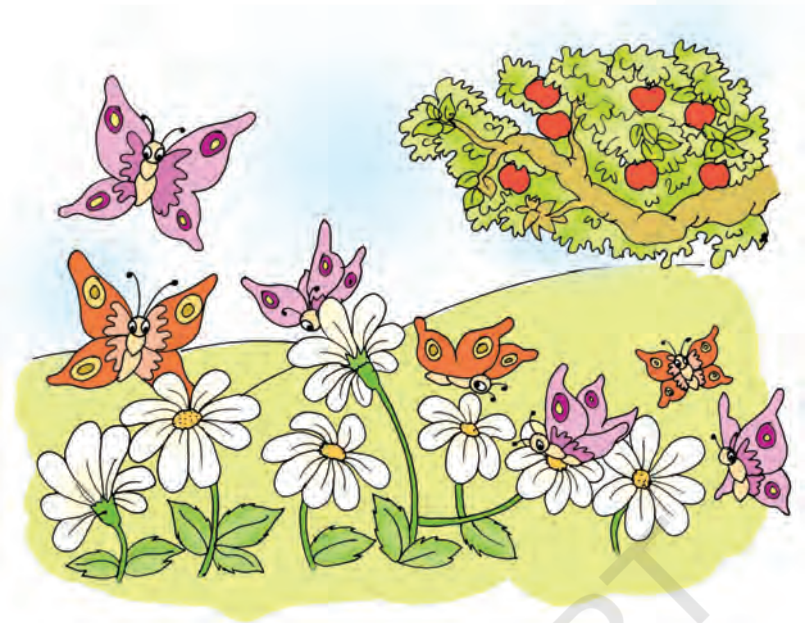

7

सात

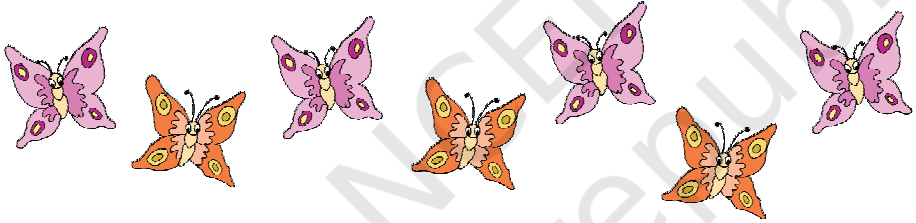

7

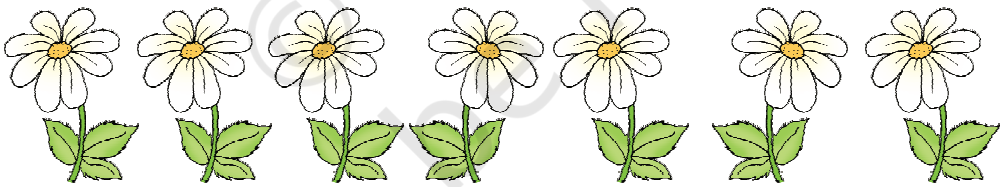

7

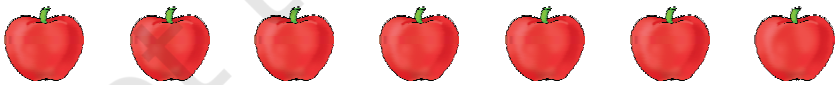

7

© NCERT not to be republished

आठ

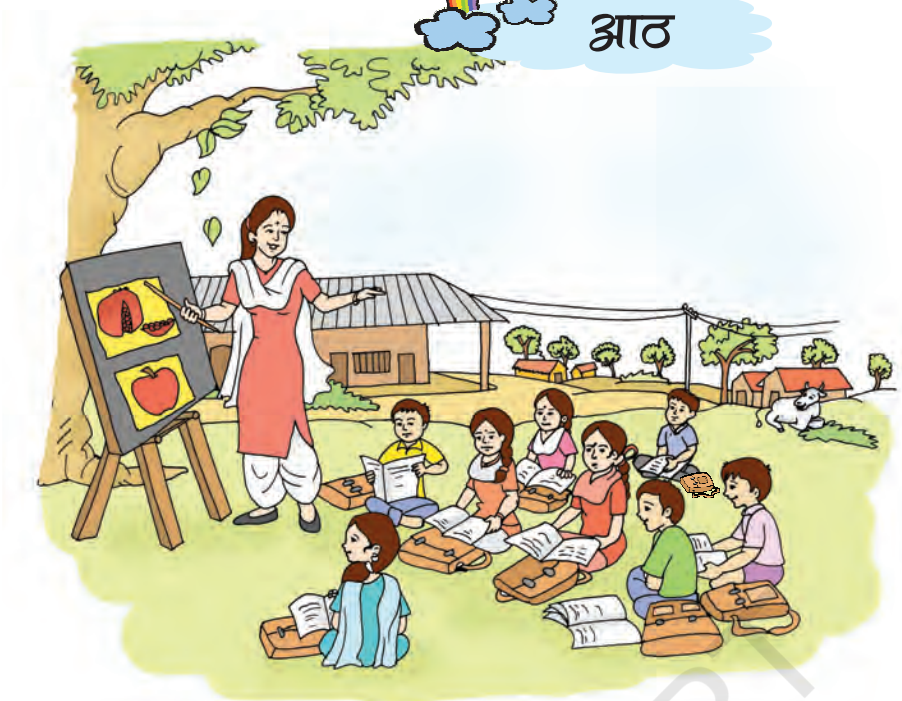

8

आठ

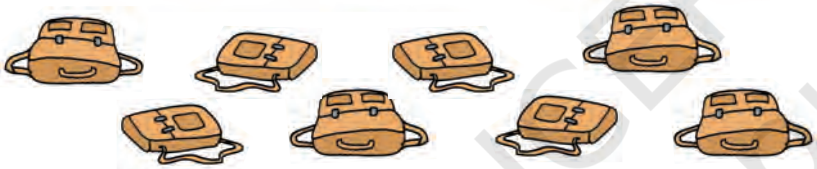

8

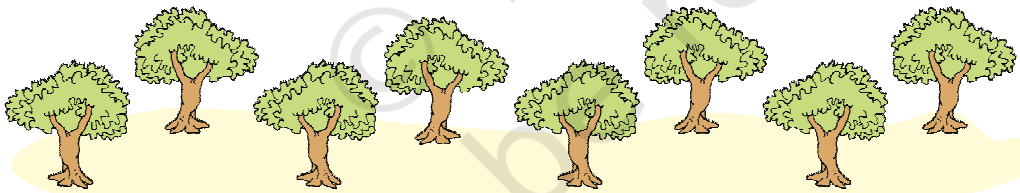

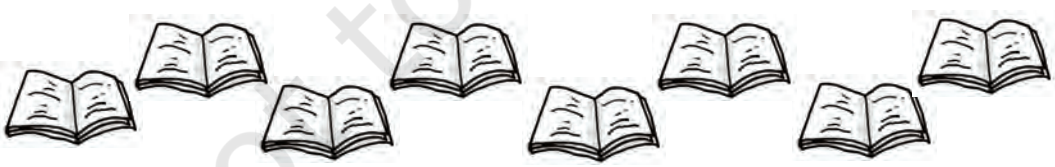

© NCERT not to be republished

नौ

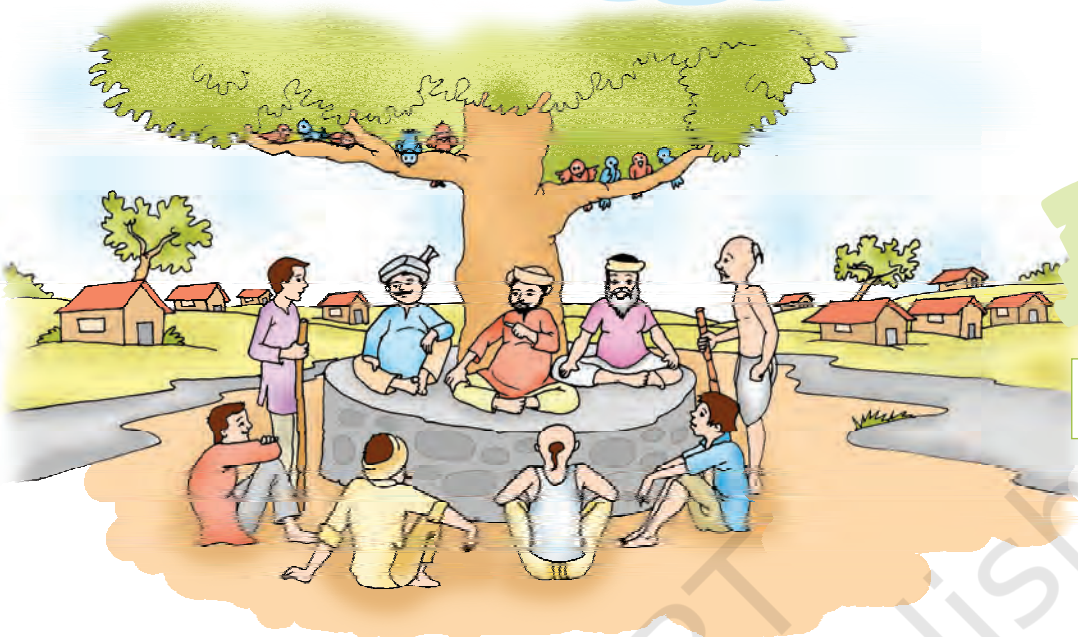

९

नौ

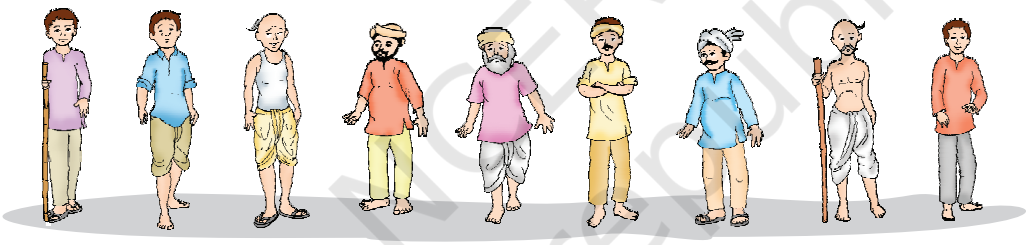

९

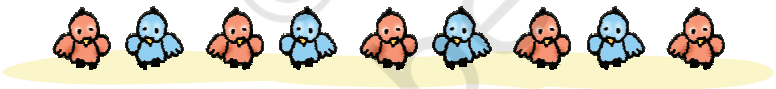

९

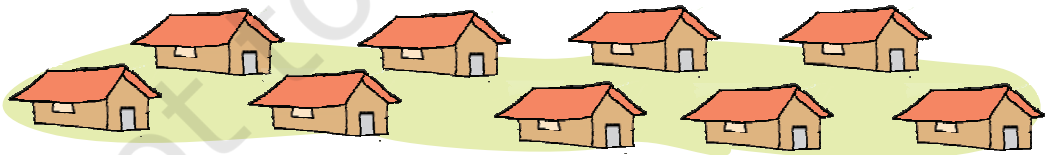

९

९

© NCERT not to be republished

गिनिए और मिलाइए।

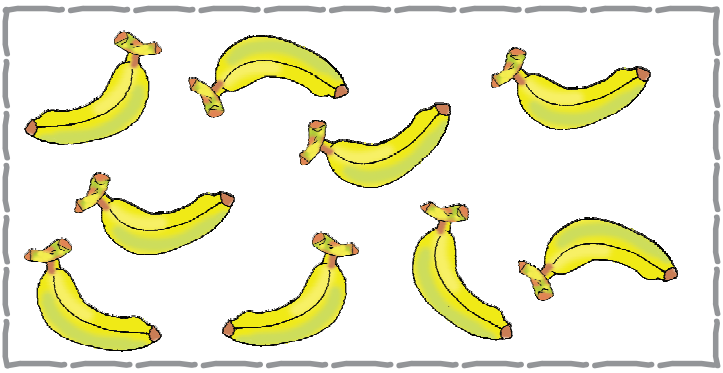

6

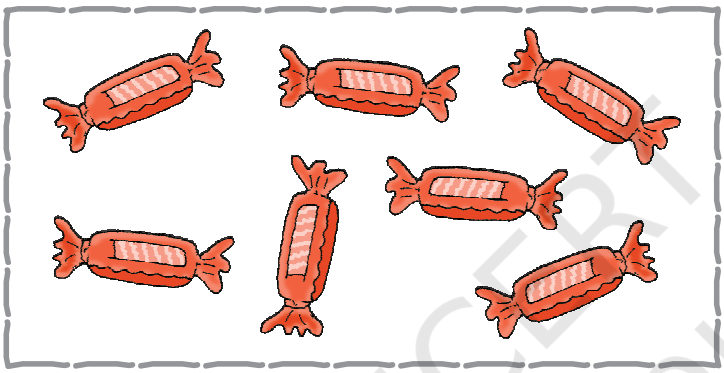

8

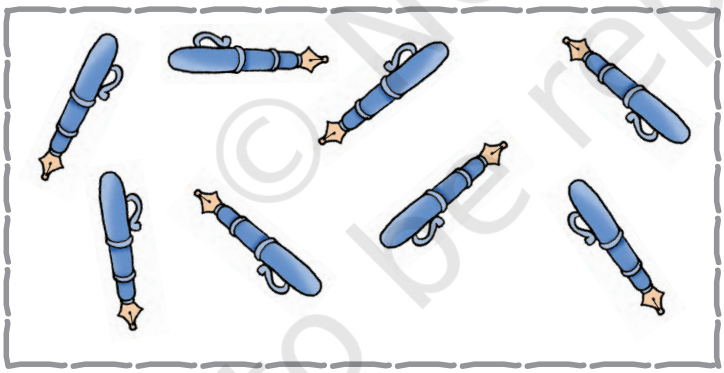

9

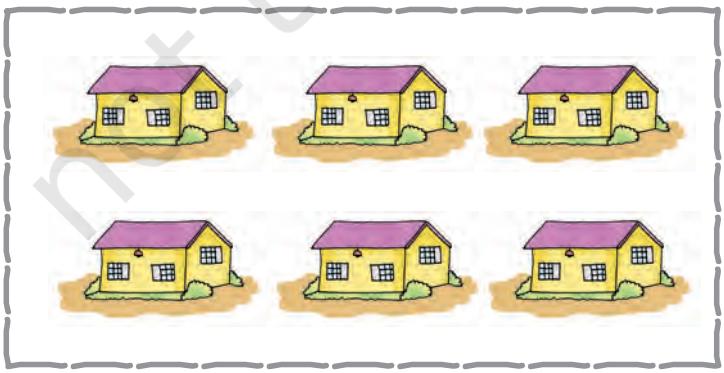

7

© NCERT not to be republished

समूह बनाइए।

6 पत्तियाँ

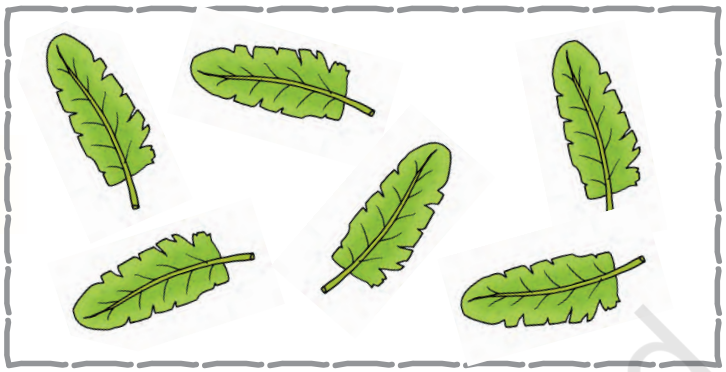

7 गिलास

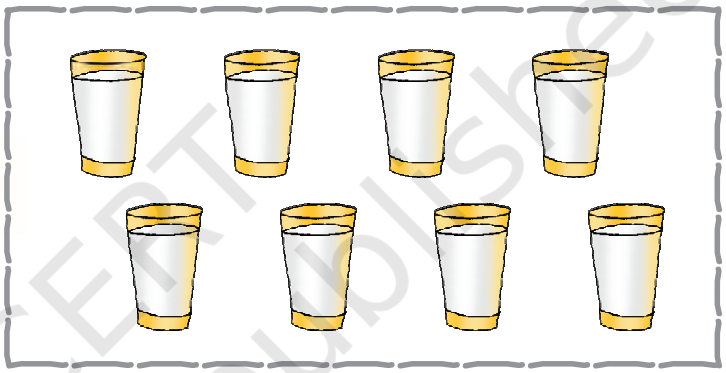

8 आलू

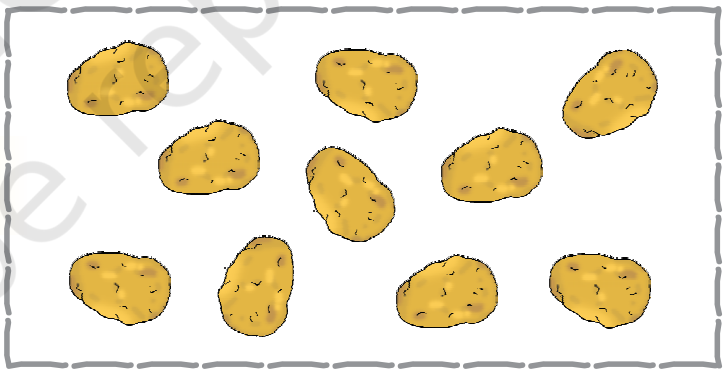

9 चींटियाँ

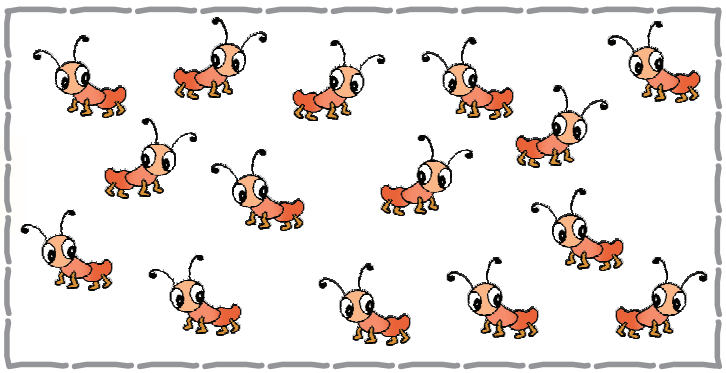

© NCERT not to be republished

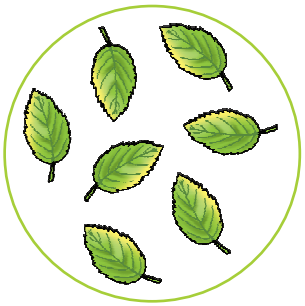

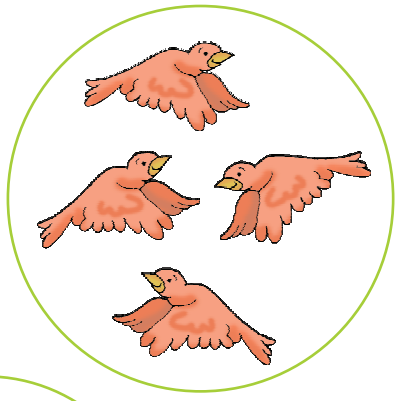

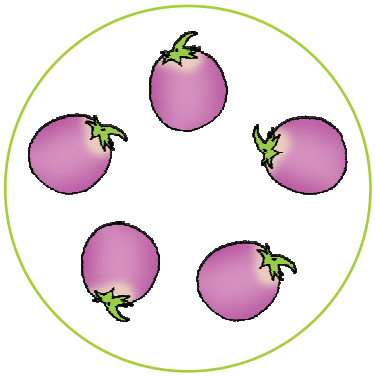

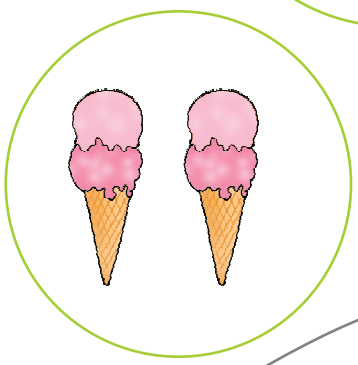

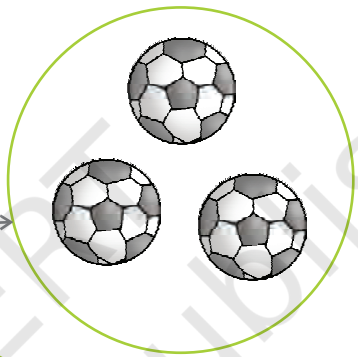

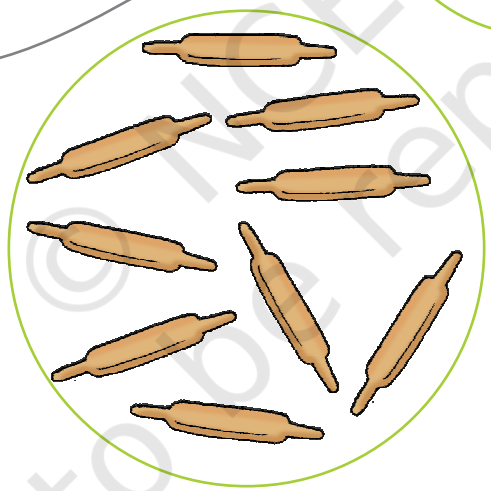

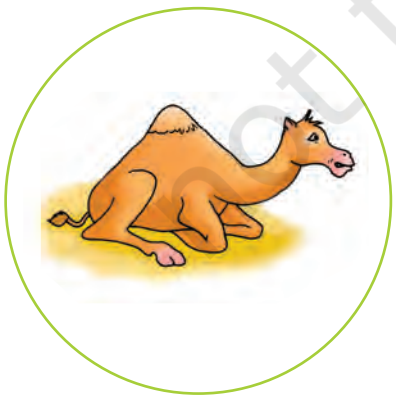

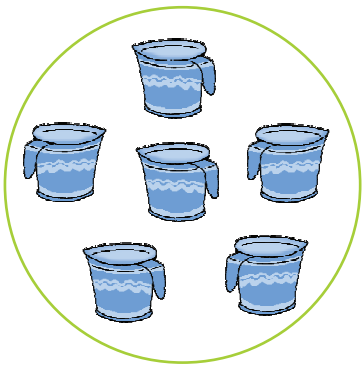

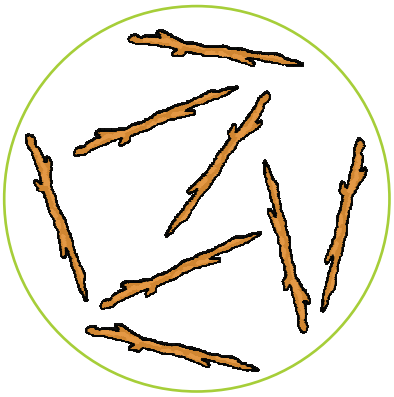

संख्याओं को चित्रों के साथ मिलाइए।

1

2

3

4

5

6

7

8

9

© NCERT not to be republished

किन्हीं 6 चिड़ियों में रंग भरिए।

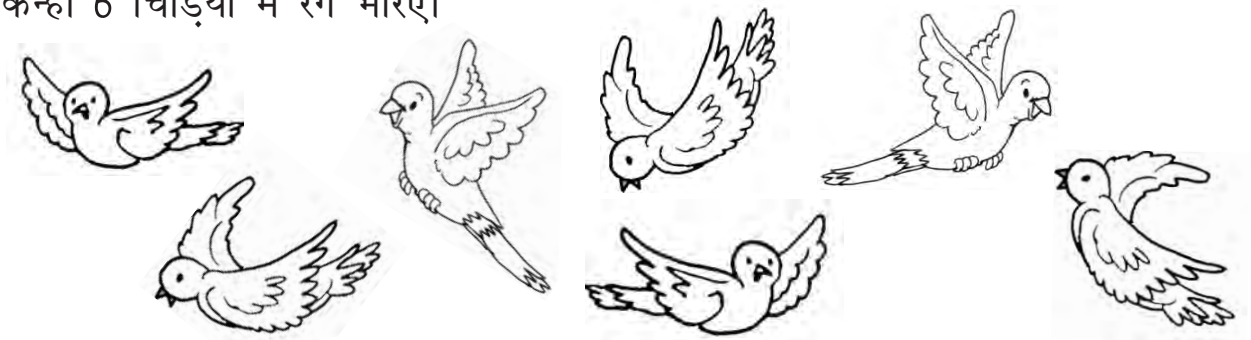

किन्हीं 9 आमों में रंग भरिए।

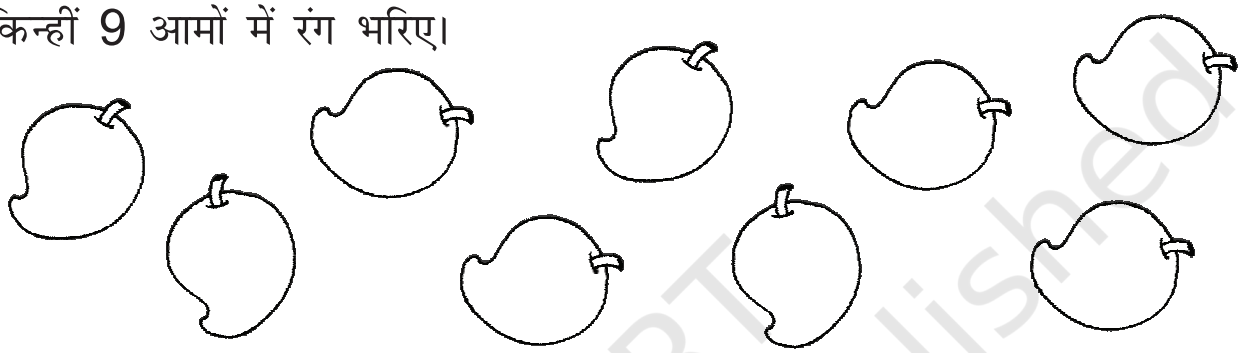

किसी 1 हाथी में रंग भरिए।

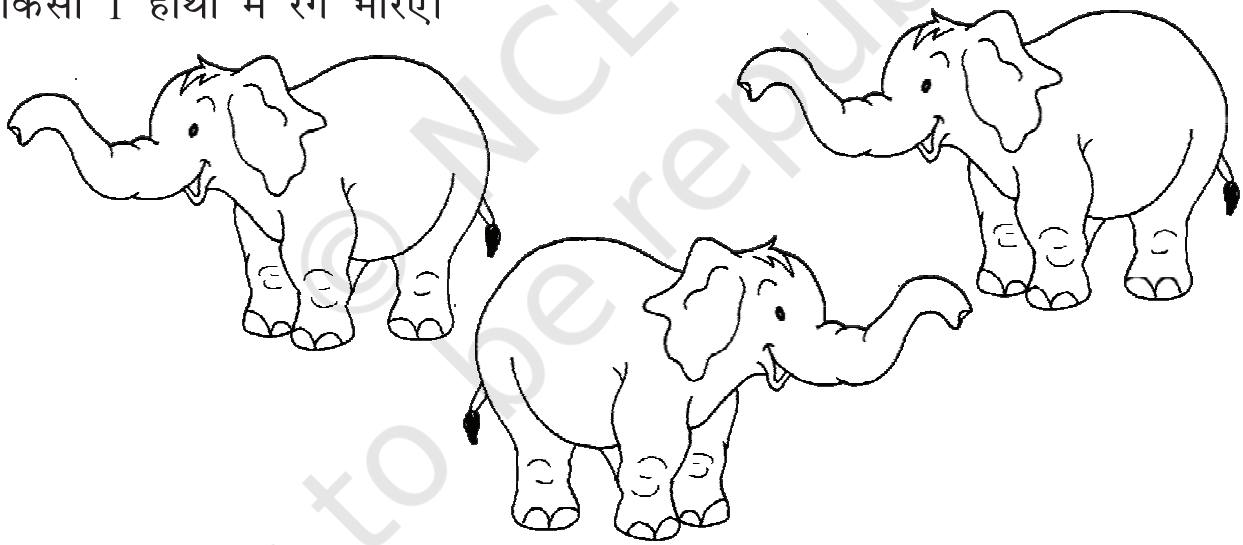

किन्हीं 7 ईंटों में रंग भरिए।

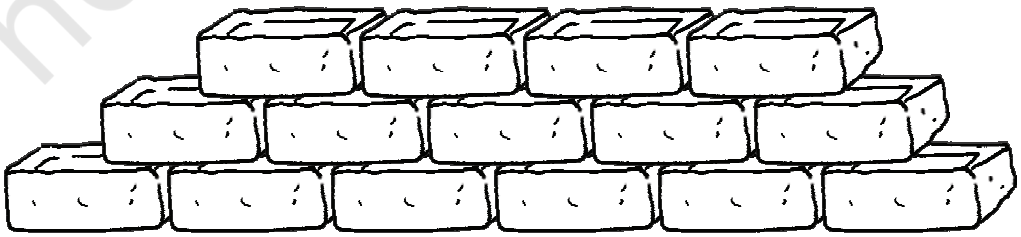

© NCERT not to be republished

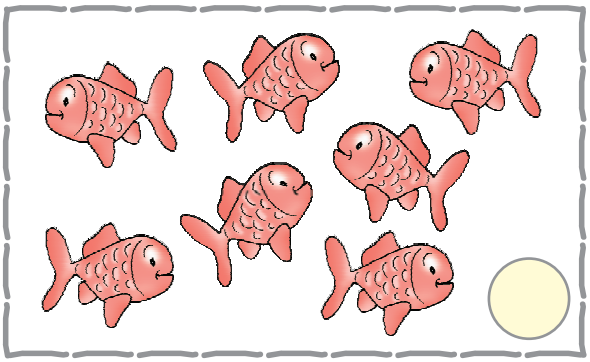

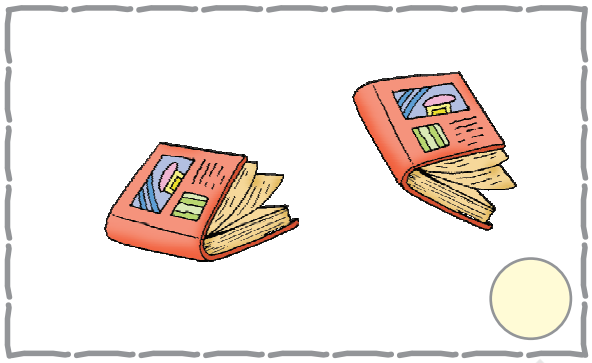

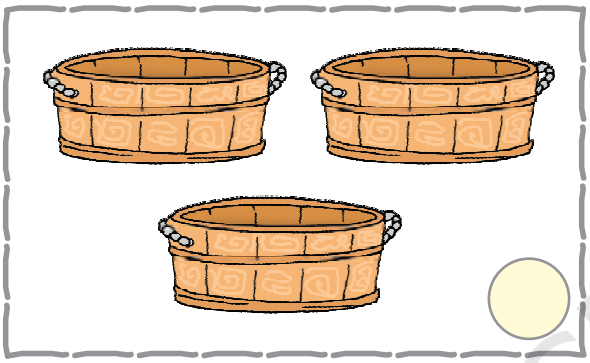

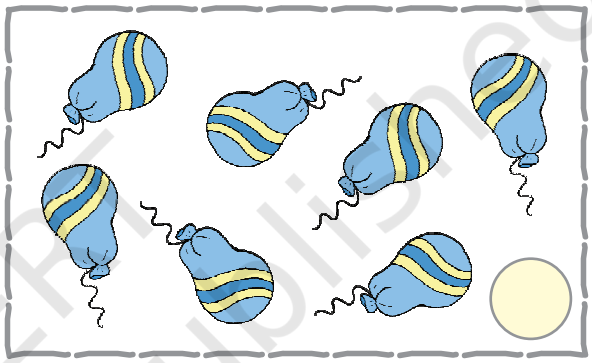

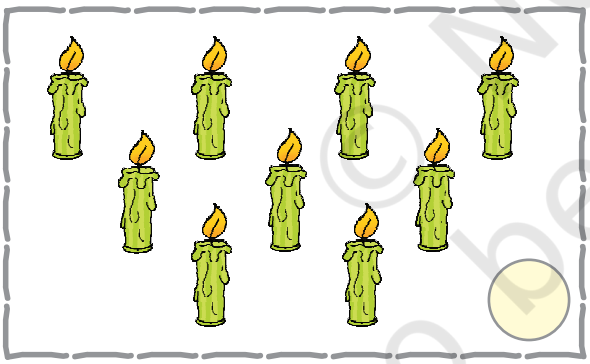

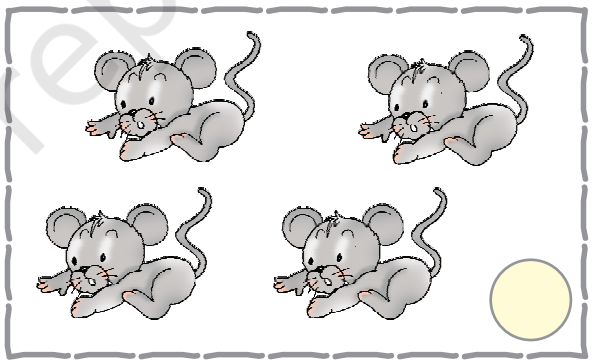

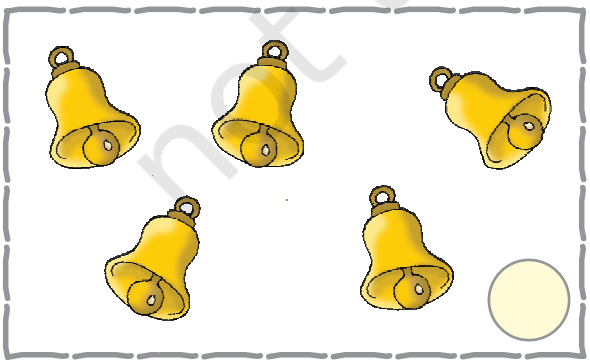

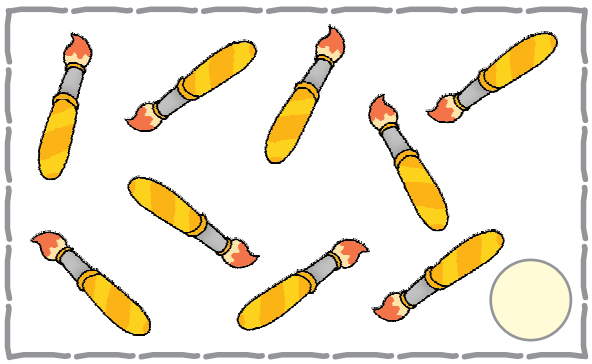

वस्तुओं के नाम बताइए और उनकी संख्याएँ गोले में लिखिए

© NCERT not to be republished

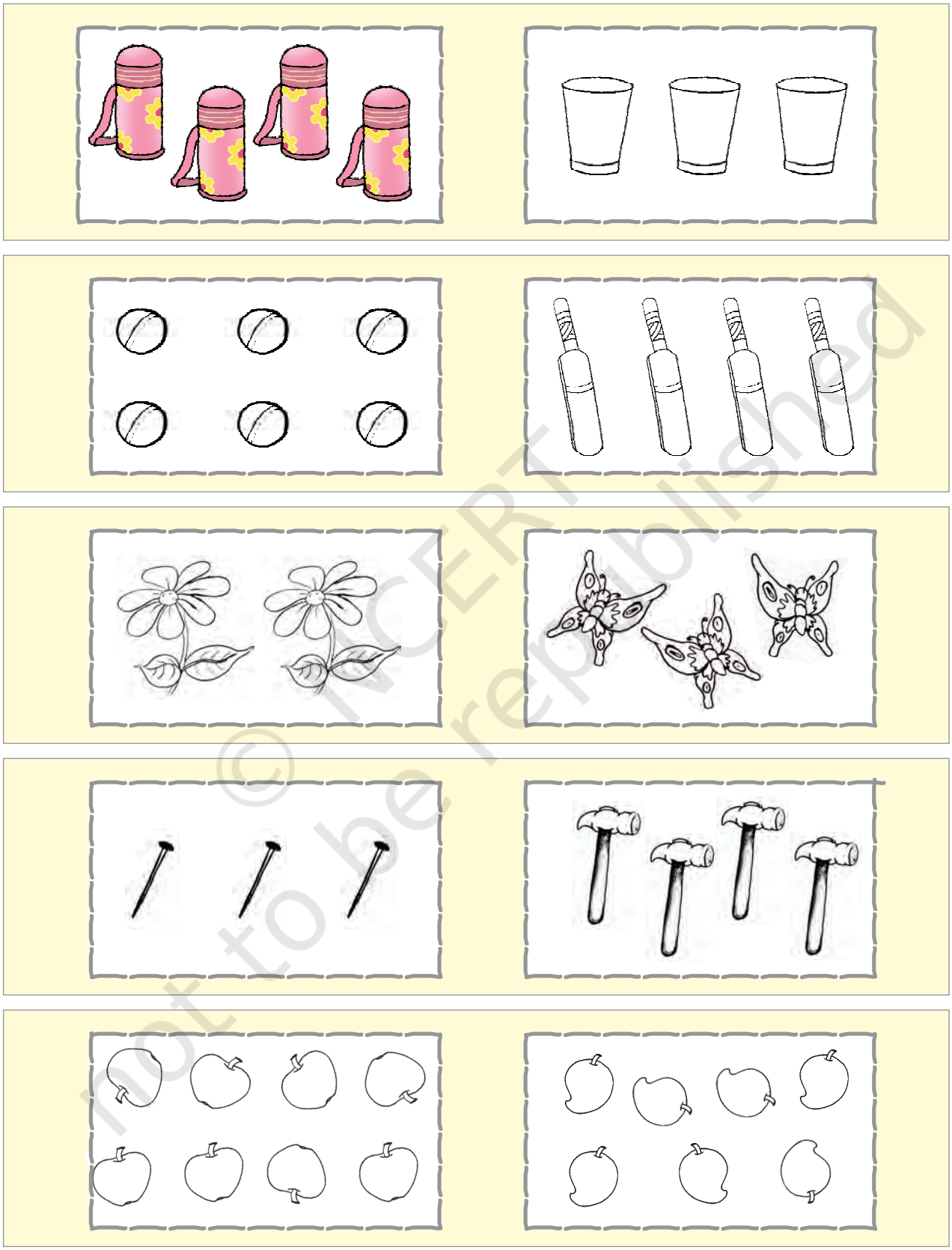

अधिक वस्तुओं वाले समूह में रंग भरिए।

© NCERT not to be republished

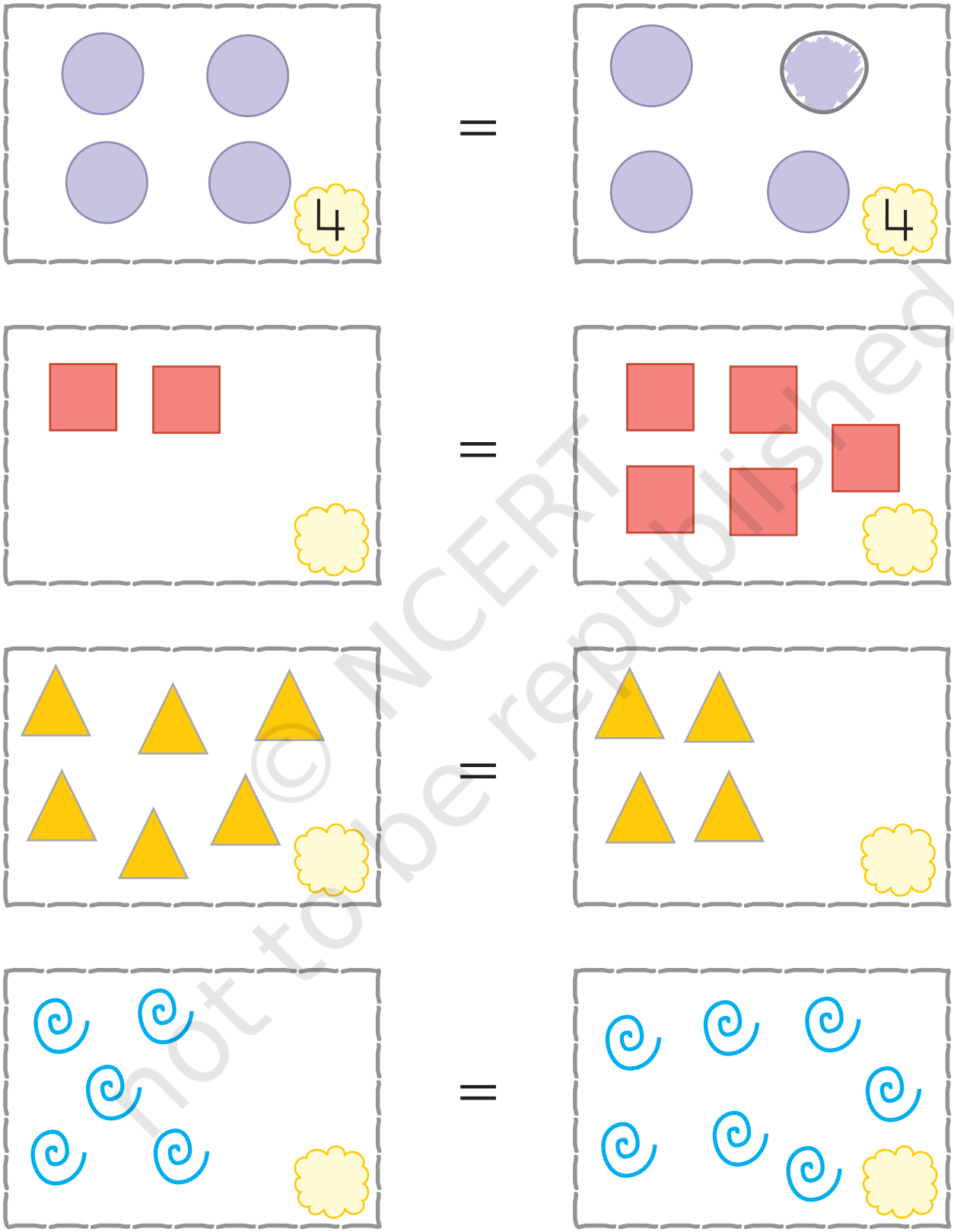

समूहों को बराबर बनाइए।

© NCERT not to be republished

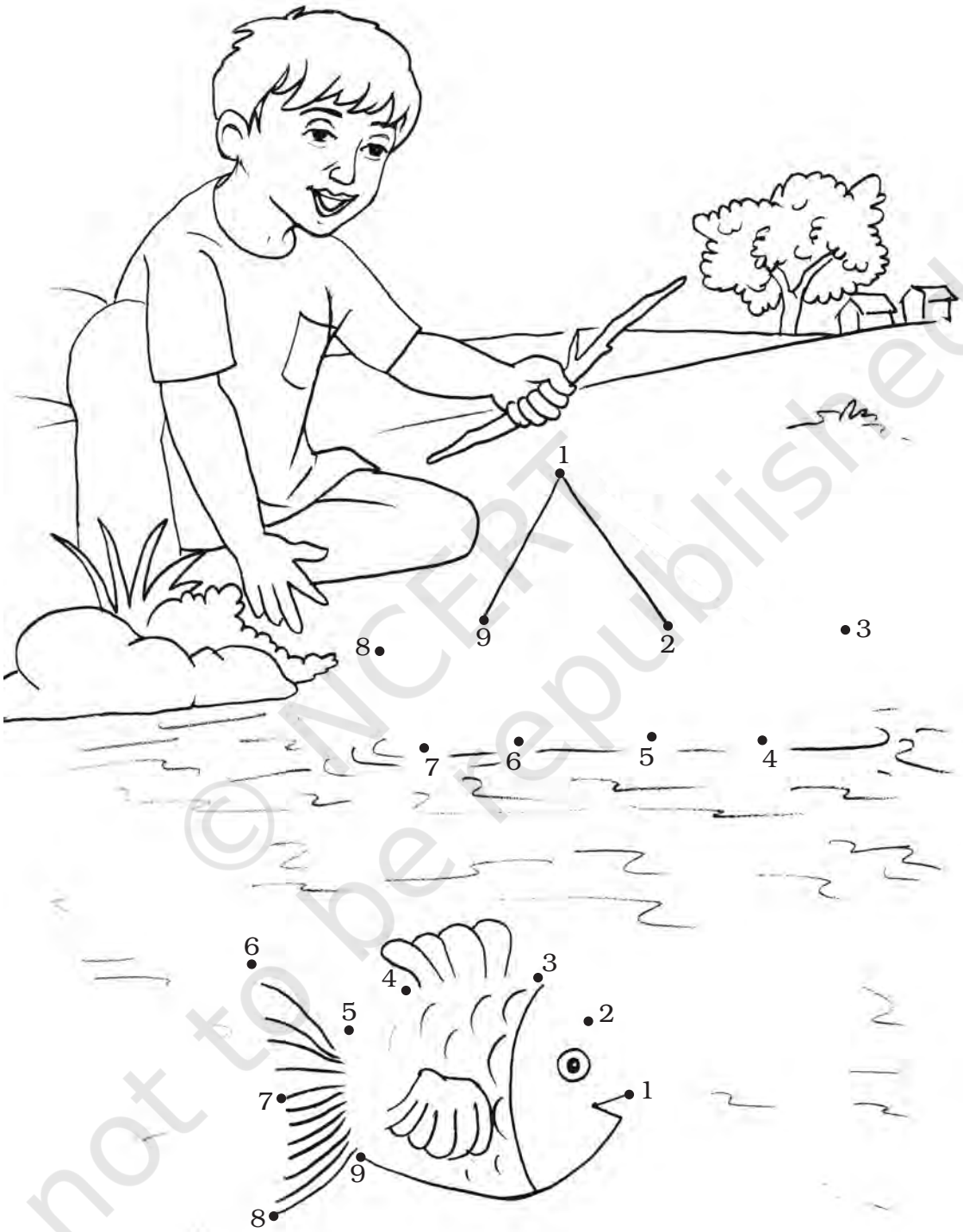

क्रम से मिलाइए।

© NCERT not to be republished

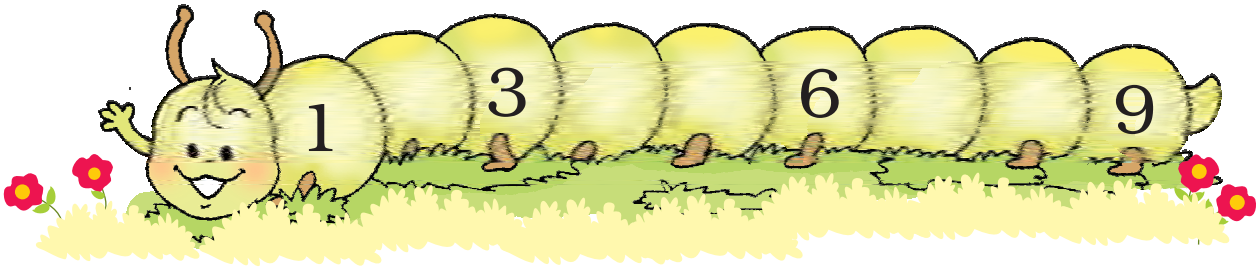

छूटी हुई संख्याएँ लिखिए।

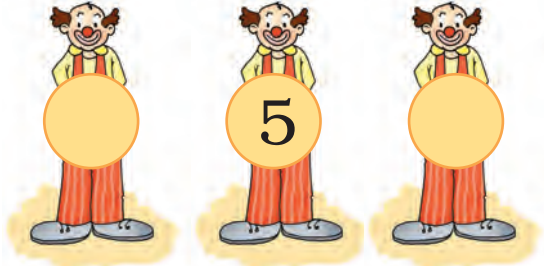

5 से पहले और बाद में क्या आता है?

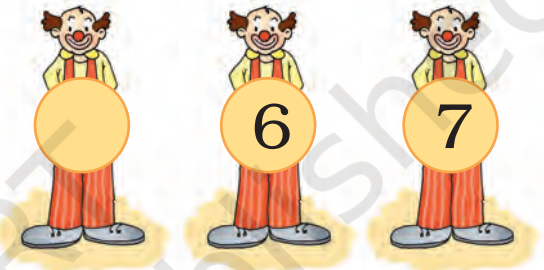

6 से पहले क्या आता है?

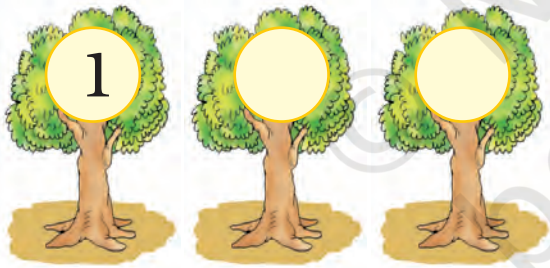

1 के बाद क्या आता है?

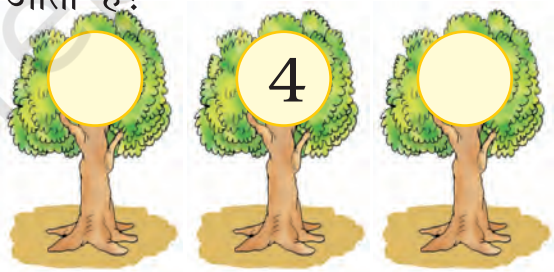

4 से पहले और बाद में क्या आता है?

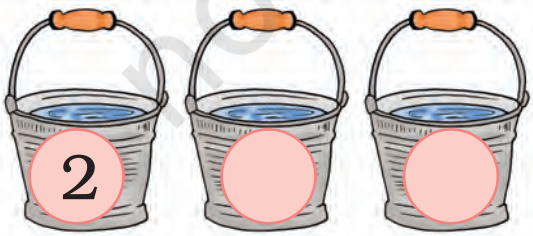

अगली संख्याएँ क्या हैं?

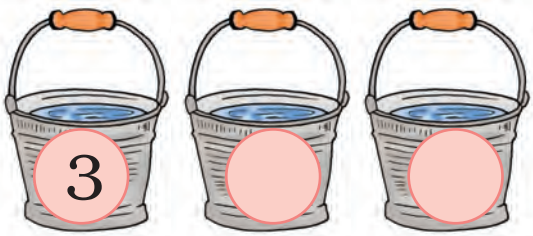

अगली संख्याएँ क्या हैं?

© NCERT not to be republished

शून्य

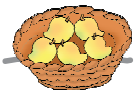

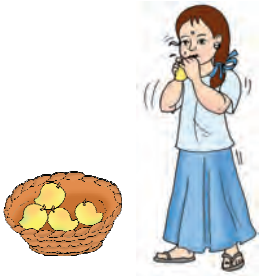

पाँच रसीले आम
टोकरी में रखे थे
माला ने खाया एक
कितने बच गए शेष?

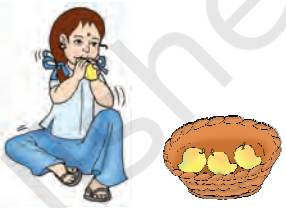

चार रसीले आम
टोकरी में रखे थे
माला ने खाया एक
कितने बच गए शेष?

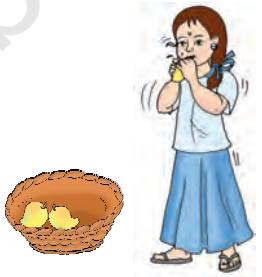

तीन रसीले आम
टोकरी में रखे थे
माला ने खाया एक
कितने बच गए शेष?

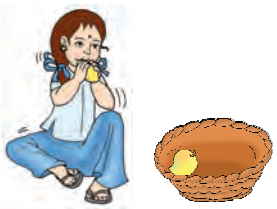

दो रसीले आम
टोकरी में रखे थे
माला ने खाया एक
कितने बच गए शेष?

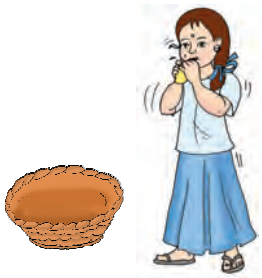

एक रसीला आम
टोकरी में रखा था
माला ने खाया एक
कितना बच गया शेष?

0

शून्य

© NCERT not to be republished

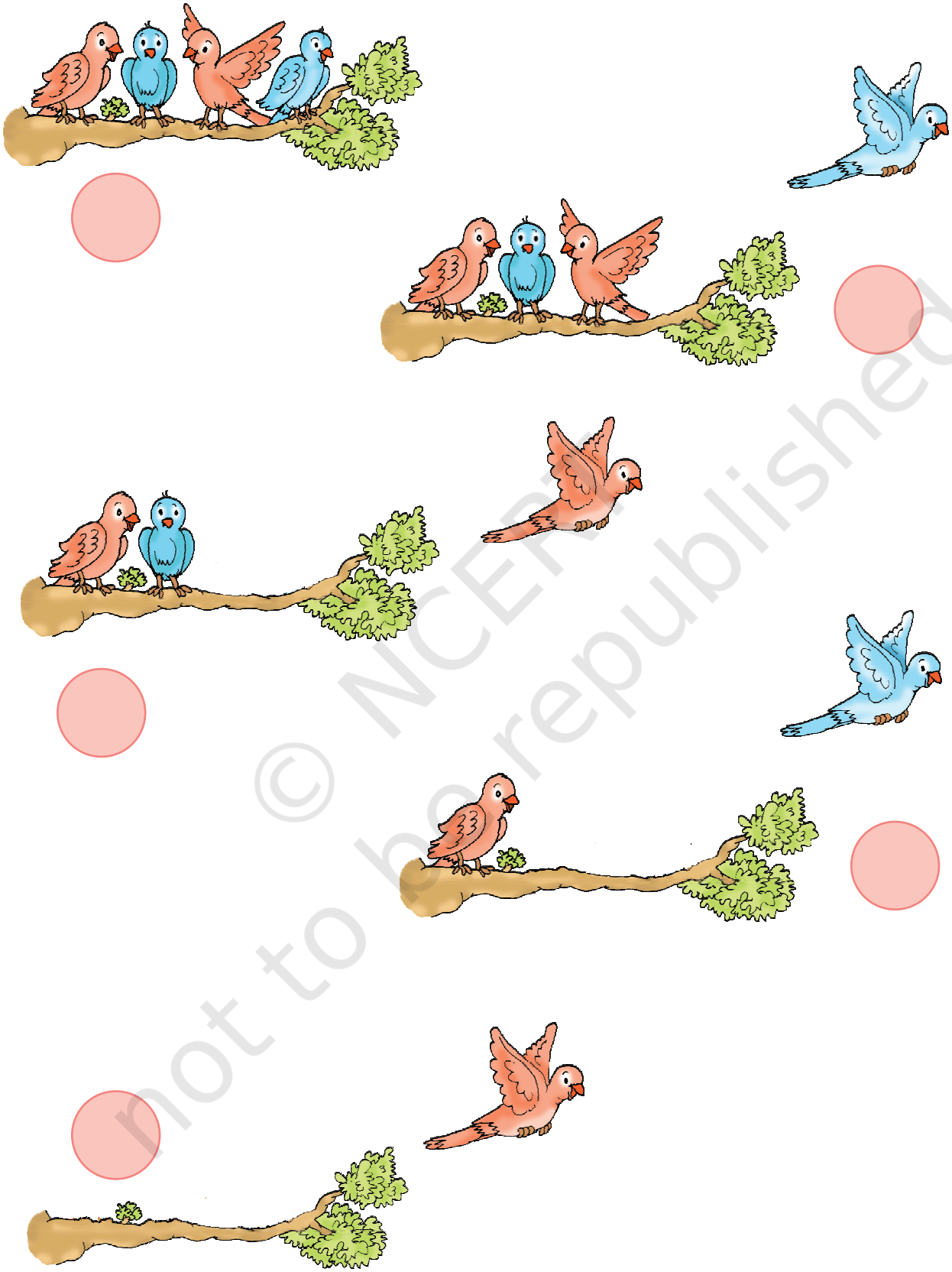

पेड़ की शाखा पर बैठी हुई चिड़ियों को गिनिए और उनकी संख्या लिखिए।

© NCERT not to be republished

पिंजरे में कितने चूहे हैं?

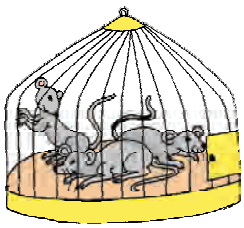

3 चूहे

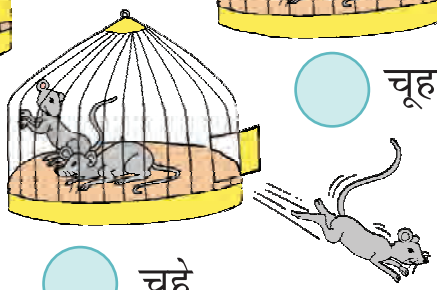

चूहे

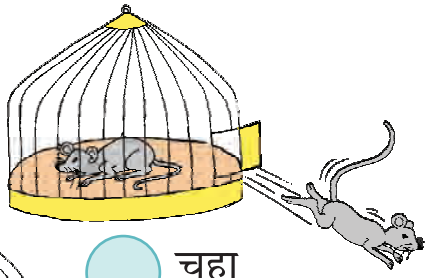

चूहा

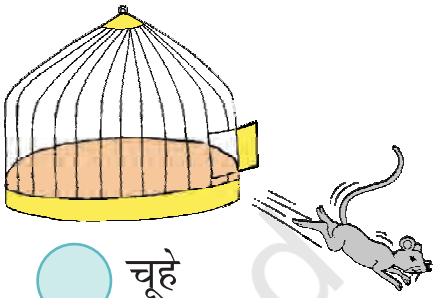

चूहे

हाथ में कितने गुब्बारे हैं?

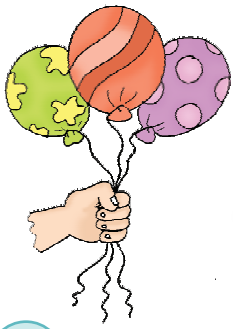

3 गुब्बारे

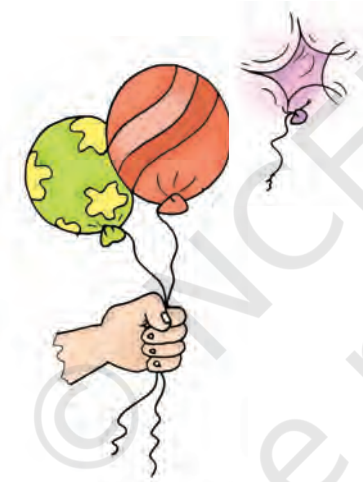

गुब्बारे

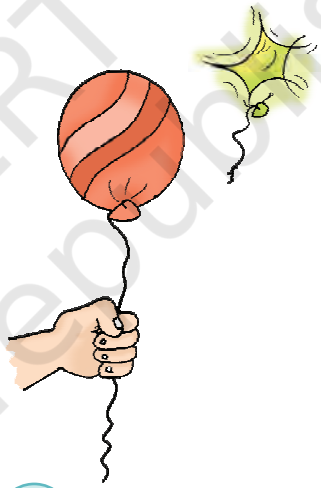

गुब्बारा

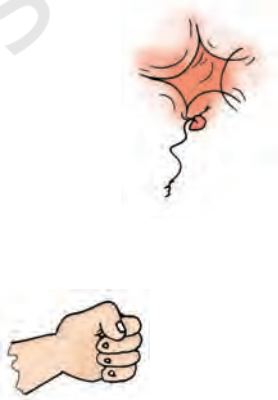

गुब्बारे

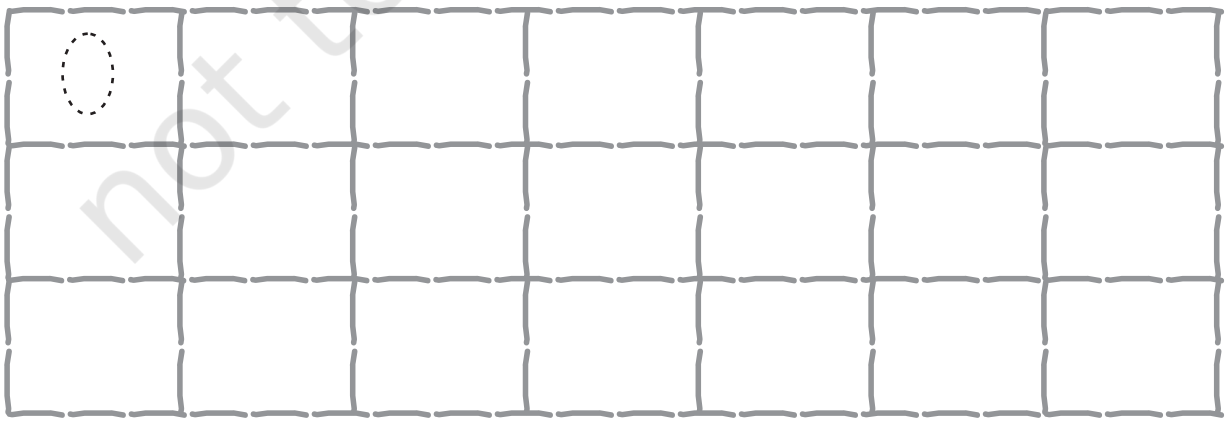

© NCERT not to be republished